## Chapter 16

# South Carolina Up to Date

**Pages 488-519**

### Section 1
**Population: More People, More Diversity**
**Pages 492-495**

### Section 2
**The Economy and the Environment**
**Pages 496-501**

### Section 3
**The Political Scene: 1980-2020**
**Pages 502-509**

### Section 4
**The Broader Culture**
**Pages 510-517**

### Chapter Review
**Pages 518-519**

### Using Technology

Log onto **https://www.sciway.net/facts/sweetgrass-baskets.html** and read about sweetgrass baskets from the Lowcountry. Why did basket makers switch to sweetgrass? What are the two basic methods of basketry brought from Africa? Why do you think these baskets have become so popular with tourists visiting our state?

### Multidisciplinary Activity: Art

Search the Internet for "Philip Simmons Blacksmith" to learn more about this talented artist blacksmith. Prepare a mobile on Simmons's life. Make sure you include examples of ironwork along with his awards and honors. At the bottom of your mobile, include a drawing of a design you would like to see made.

CHAPTER 16

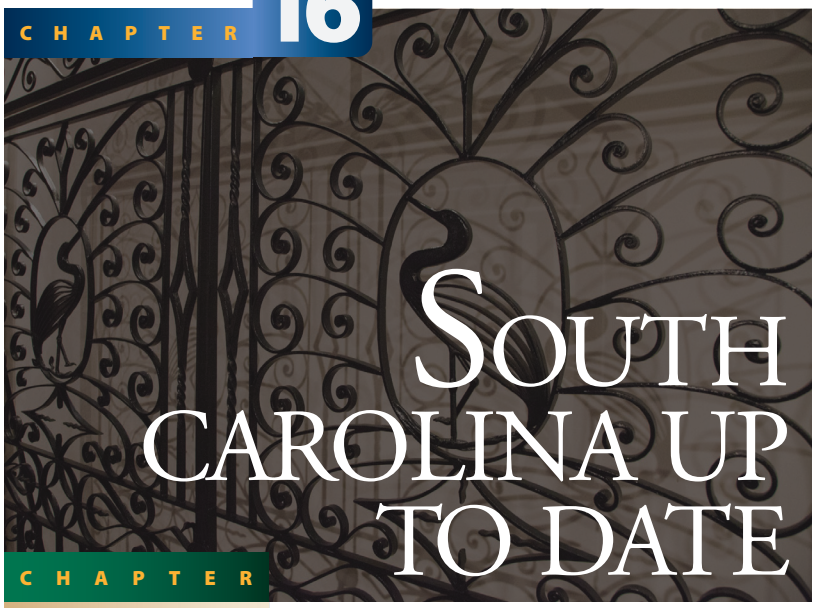

# South Carolina Up to Date

CHAPTER PREVIEW

**PEOPLE:** Philip Simmons, Ronald Reagan, George H. W. Bush, Bill Clinton, George W. Bush, Barack Obama, Donald Trump, Joe Biden, Richard W. Riley, Carroll A. Campbell Jr., Ernest A. Finney Jr., Jean Toal, David M. Beasley, James H. Hodges, Mark Sanford, Nimrata "Nikki" Randhawa Haley, Henry McMaster

**PLACES:** Fripp Island, Mullins, Greenwood, Belton, Winnsboro

**TERMS:** quota, affluent, per capita, globalization, multiplier effect, conflict of interest, weapons of mass destruction (WMD), Great Recession, Education Improvement Act (EIA), voucher, culture, popular culture, Spoleto Festival USA

**South Carolinians are very creative people, and they express** their creativity in many different ways. The ancient art of coiled basket making was brought to South Carolina by enslaved people from Africa. They had used the baskets in Africa for storage and for the processing of rice. The baskets are made mostly of Lowcountry sweetgrass, with pine needles for decoration. The coils are bound together by strips from palmetto leaves. Though they were work baskets in the past, most are now made "for show." The descendants of those African rice growers make incredibly beautiful baskets with intricate designs. In Charleston, sweetgrass basket makers sell their art on the streets.

In Charleston, there are many examples of ironwork decorating the houses and gardens. The most creative of these pieces produced by blacksmiths are works of art. In the last several decades, many of the most beautiful were made by Philip Simmons, who died in 2009. Simmons has been honored in our state and the nation for "poetry in ironwork." Several hundred of his gates, ornamental window guards, and balconies grace the city. They give Charleston some of the charm that keeps tourists flowing in.

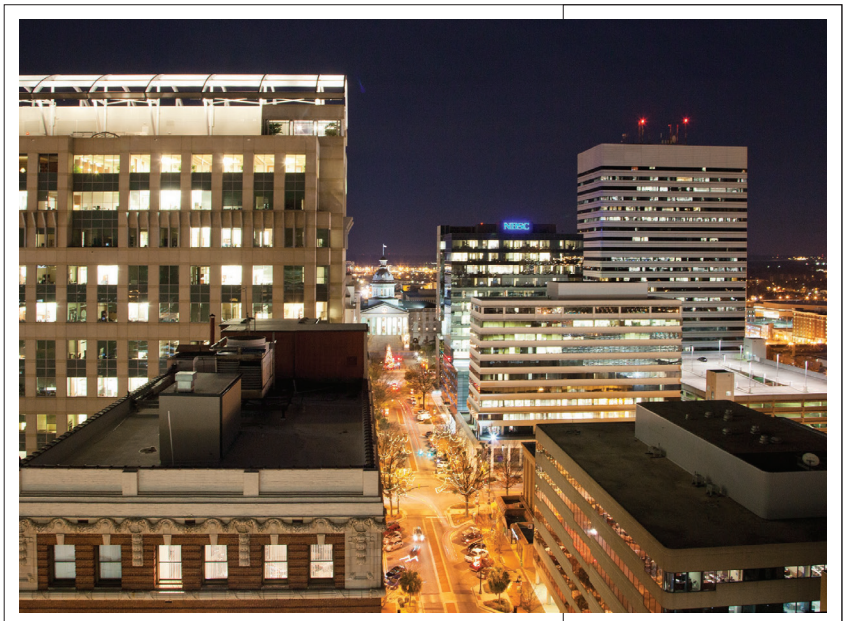

Writing is a more traditional form of creativity. One of the best known and most popular of South Carolina's many excellent writers was Pat Conroy. Though not born in South Carolina, he moved to Beaufort in his



### State Standards

**Key Concept** Progress

**Standard 5** **Demonstrate an understanding of the impact of world events on South Carolina and the United States from 1929 to present.**

**Enduring Understanding** **As a result of new perspectives on national security following World War I, South Carolina continues to benefit from and contribute to national and global communities. Additionally, civic participation and social change altered South Carolina's social standing and political alignment.**

high school years, went to college at the Citadel, and chose to live on Fripp Island near Beaufort. He once said, "In their season, I gorge myself with fresh peaches, which always make me happy that I found South Carolina when I was a boy, or that it found me." His books demonstrate the deep impact of the Lowcountry's geography and the state's people on his life and writings. Many millions have read his books. Some of his best-known books, *The Water Is Wide* (movie title, *Conrack*), *The Great Santini*, *The Lords of Discipline*, and *The Prince of Tides* were made into popular movies. In all of his books, he creatively used his family history and the geography of South Carolina to weave wonderful stories. Conroy, who died in 2016, has been called "America's favorite storyteller."

Four of those creative South Carolinians have become astronauts for the United States space program. Charles F. Bolden Jr. of Columbia flew 4 missions into space and was head of the National Aeronautics and Space Administration (NASA) from 2009-2017. Frank L. Culbertson Jr. of Holly Hill spent 129 days on the International Space Station in 2001. Charles M. Duke of Lancaster is one of 12 humans who have walked on the moon. Ronald E. McNair of Lake City flew one space mission, but died on the second when the *Challenger* exploded on takeoff. These men combined creativity with bravery, hard work, curiosity, and persistent study.

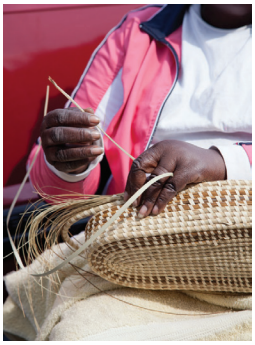

**Opposite page, above:** This amazing gate by Philip Simmons is in the State Museum. **Above:** Gullah artists still make beautiful baskets. **Top:** Columbia, our state capital, is South Carolina's largest city.



## Notes

## Writing Skills

Google "Pat Conroy" and read about his life, his writing, and his interests. Try your hand at storytelling by writing a brief narrative about your own life and family. Start with a real incident, then expand it creatively to share something about yourself with others.

Using a technique of your own choosing (check out "62 School Project Ideas/Reading Worksheets"), prepare a report on Pat Conroy's life. Teacher Note: After collecting the stories, choose some to read aloud. (Check with the writer beforehand to make sure it is okay to share with the class.)

## Teacher Note

The website **www.infoplease.com/ipa/A0108268.html** provides summary information about South Carolina in the past and today. It is an immediate link to current people, facts, and figures. Also, **www.sciway.net/today/** gives students up-to-date maps and information about festivals and interesting places to go. In addition, it leads to current webcams and political blogs. (The latter might require teacher direction and approval.)

**Note:** Websites appear, disappear, and change addresses constantly. The Internet addresses included throughout this program were operative when the text was published.

## Finding New Homes

Now that the space shuttles have retired from active duty, some of them are finding their way to new venues. Where are the surviving shuttles located now? What purpose will they serve in their new locations? Teacher Note: The names of all the shuttle vehicles are *Atlantis*, *Challenger*, *Columbia*, *Discovery*, *Endeavour*, and *Enterprise* (which was a test vehicle and never flew in space). Of course, *Challenger* and *Columbia* were lost in tragic accidents.

## Is It Real?

What is your opinion of the reality shows that have filled our television screens for a number of years? Do you think their popularity will last? Why or why not? What do you predict will be the "next big thing" in entertainment?

## Teacher Note

Discuss in what ways the Kindle and the other new reading platforms have changed our country.

## Just Curious

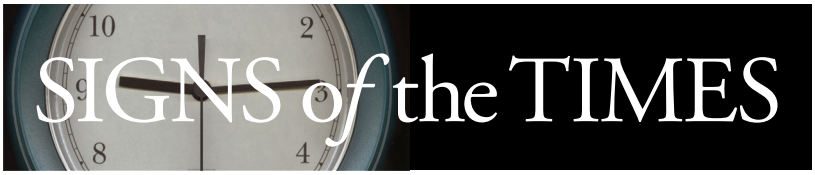

In your opinion, will hybrid cars and plug-in electric cars become the primary automobiles of the future? Why or why not?

# SIGNS of the TIMES

### POPULATION

In 1980, South Carolina's population was 3,122,814, or 103.4 persons per square mile. In 2019, South Carolina's estimated population was 5,148,714, or 165.5 persons per square mile.

### EXPLORATION

NASA's space shuttle program began with the launch of *Columbia* in 1981 and ended with the last flight of *Atlantis* in 2011. NASA's *Juno* spacecraft, which was launched in 2011, began orbiting Jupiter in 2016. NASA's *InSight* lander reached Mars in 2018.

### MUSIC

Ex-Beatle John Lennon was assassinated in 1980. Music of the 1990s went in many directions: heavy metal, grunge, alternative, hip hop, and country music. Downloading has displaced CDs as the preferred method of purchasing and collecting music.

### ENTERTAINMENT

The 3-D movie made a comeback in the 1980s and 1990s. The success of films like *Avatar* and *Life of Pi* guarantees that 3-D movies are here to stay. Reality television got its start in 1992 with MTV's *The Real World*, but it was the 2002 debut of *Survivor* that launched the reality show era. Talent contests like *American Idol* and *Dancing with the Stars* have given viewers a chance to participate by voting for their favorites.

### LITERATURE

Author J. K. Rowling released the first Harry Potter novel in 1997. The last book in the series, *Harry Potter and the Deathly Hallows*, was published in 2007. The way we read books and magazines changed in 2007 when Amazon released the first Kindle e-reader.

### SCIENCE & TECHNOLOGY

DNA was first used in 1987 to convict a criminal. In 1990, the Hubble Space Telescope was launched by space shuttle *Discovery*, with South Carolinian Charles Bolden in the crew. Apple Inc. introduced the iMac computer in 1998, the iPod in 2001, the iPhone in 2007, and the iPad in 2010.

### TRANSPORTATION

The minivan, introduced in 1983, and the SUV began to surpass the station wagon in the 1990s. Hybrid cars and plug-in electric cars help to combat the rising cost of gas.



## Notes

FIGURE 25

## Timeline: 1980 to the Present

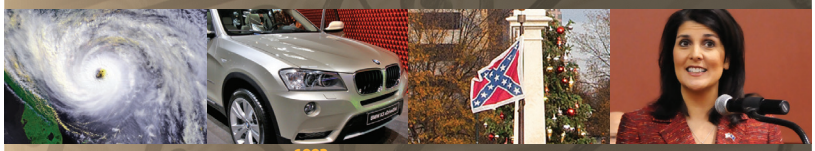

**1980 1985 1990 1995 2000 2005 2010 2015 2020**

**1988** Jean Toal became first woman state Supreme Court justice

**1989** Hurricane Hugo devastated South Carolina

**1989** Berlin Wall fell, leading to reunification of Germany

**1990** FBI sting operation resulted in convictions of legislators and lobbyists

**1990** America liberated Kuwait in Gulf War

**1991** Cold War ended with breakup of Soviet Union

**1984** State legislature passed the Education Improvement Act

Ernest A. Finney Jr. became first African American state Supreme Court justice

**1986** U.S. space shuttle *Challenger* exploded after takeoff

**1993** Legislature authorized consolidation of state agencies into departments

State settled Catawba land dispute

**1994** BMW built its first automobile plant outside of Germany at Greer

Republican Party gained control of state House for first time since Reconstruction

**2000** Confederate flag removed from State House dome and moved to Confederate monument

Confederate submarine *H. L. Hunley* recovered outside Charleston harbor

**2001** Al-Qaeda terrorists used planes to attack the U.S. on September 11

U.S. and allies launched Operation Enduring Freedom in Afghanistan

**2003** U.S. invaded Iraq

U.S. space shuttle *Columbia* exploded upon reentry

**2004** Congaree National Park created

**2007** U.S. economy faltered in the Great Recession

**2010** Nikki Haley elected first woman and first minority governor

**2011** Boeing opened final assembly plant in North Charleston for the 787 Dreamliner

**2011** Earthquake and tsunami devastated Japan

U.S. combat troops left Iraq

**2012** South Carolina elected 7 representatives to Congress

**2015** Mass shooting at Charleston's Emanuel AME Church killed 9; Confederate flag removed from State House grounds

**2017** Nikki Haley became U.S. ambassador to the United Nations



## Divide and Conquer

Divide a piece of paper into quarters. Place one section title from this chapter (e.g., Population: More People, More Diversity) in each quarter. Then skim through the chapter, looking at the subheadings and at the pictures, to get a sense of what each section contains.

Place each timeline event under the heading that fits it best. If some don't seem to fit any category, write them on the back of your paper.

Do those "uncategorized" events follow any patterns? Can they be fit into additional categories of your design? Can you see any trends regarding modern times in South Carolina and the wider world by dividing the timeline this way?

## Notes

## Section 1

# Population: More People, More Diversity

## INTRODUCE

### Outline

A. United States Population Trends
B. South Carolina Population Trends

### Materials

**Textbook, pages 492-495**
**Student Workbook**
**171** *Vocabulary Matching*
**172** *Population Growth in South Carolina*
**173** *The People of South Carolina*
**Teacher Tech Website**
Lesson Plan
Guided Reading, **16-1**
**mystatehistory.com**
Online Textbook

### Critical Thinking

Google "Immigration Quotas" and review websites dealing with such quotas. One example can be found at **http://historymatters.gmu.edu/d/5078**. Think about our nation's history and why you think non-Western European countries were given such low quotas while Western European countries received such high quotas. Was this racism or nationalism? Do you agree or disagree with a quota system? Teacher Note: You can examine current quota statistics at **www.immigralaw.com/english/immigrationquotas.html**.

SECTION 1

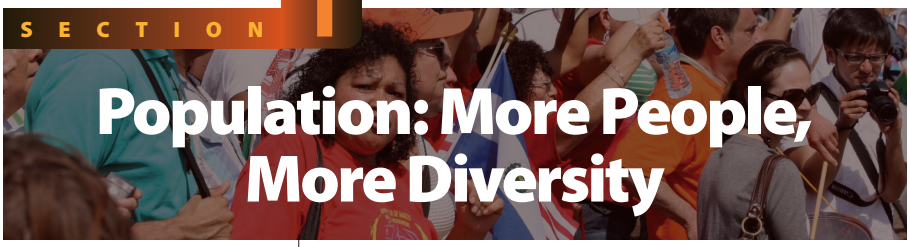

# Population: More People, More Diversity

**Opposite page, above:** More than half of the foreign-born residents of the U.S. are from Latin America, and many entered illegally. The question of what should be done about illegal immigrants has become a major political issue. This demonstration is for immigrants' rights. **Opposite page, below:** Columbia is the center of the largest metropolitan area in the state.

**AS YOU READ, LOOK FOR**

- new national population trends resulting from the 1965 immigration law;
- new state population trends brought about by the influx of African Americans and Hispanics;
- problems caused by population movement from rural to urban and suburban areas;
- terms: **quota, affluent, per capita.**

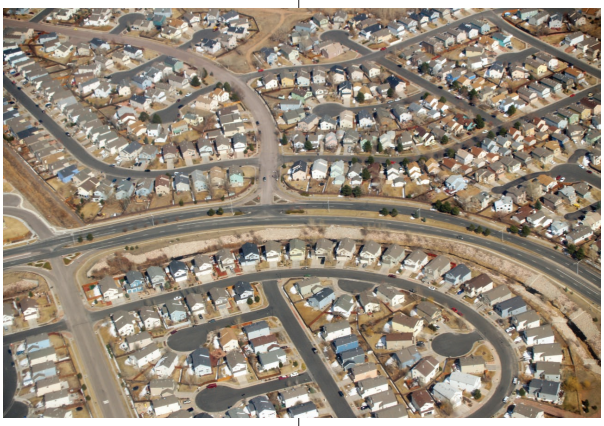

**Above:** Population increases in the United States have led to the rapid growth of suburbs, sometimes called "urban sprawl."

**The 2019 U.S. Census Estimates** revealed some interesting information about the residents of the nation and our state. The population of both is growing larger and more diverse with each decade. Both trends are boosted by a new immigration law passed in 1965. That law was designed to remove the stain of racism that had been evident in the immigration quota laws of the 1920s. A **quota** is an official limit on the number or amount of people or things that are allowed. Those laws had sharply restricted the number of foreigners who could come in, and set quotas on the numbers that could come in from each country. Those quotas were prejudiced against any non-Western European countries.

## United States Population Trends

The new immigration law of 1965 encouraged foreigners with certain skills and good education to apply for admission. It also gave preference to relatives of people already here, in order to reunite families. The impact of



### State Standards

**State Standard 5** (T488)

**The student will:**

**8.5.E Utilize a variety of primary and secondary sources to analyze multiple perspectives on the cultural changes in South Carolina and the U.S.**

the act has been enormous. Skilled and educated people have come by the thousands. Relatives, some skilled, some not, have come by the millions. The population of the United States increased from 179.3 million to 328.2 million between 1960 and 2019. Immigration contributed over 44 million people to that expansion, most coming from Latin America, Asia, and Africa.

In 1960, there were fewer than 10 million foreign-born residents of the United States (5.4 percent of total population). Most of these were from Europe. In 2019, there were 44.6 million foreign-born residents (13.6 percent of total population). Over half were from Latin America. The Hispanic population is the fastest-growing ethnic group in America, and by 2010 was more numerous than the African American population.

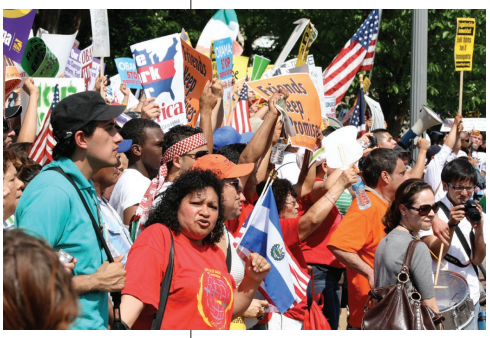

The mix of Europeans, African Americans, and American Indians that had been the tradition in America for four hundred years was changing. The population was getting a revitalizing injection of fresh blood and new traditions, foods, music, religions, and ideas. Like most changes, the new immigration has aroused controversy and much resistance.

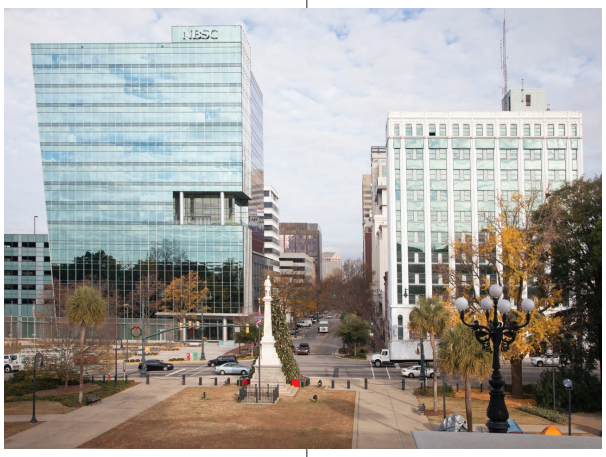


## South Carolina Population Trends

The population of South Carolina grew even faster than that of the United States in the past sixty years. While the national population grew by 80 percent between 1960 and 2019, the number of Palmetto State residents more than doubled. Most of those came from urban areas of the Rustbelt. Many were retirees settling on the coast for their "golden years." But many were management professionals of large corporations who came for only a few years, then were replaced by other newcomers. So much mobility was a challenge to the state's traditional "friends-and-neighbors" approach to life and politics. In 2019, more than half the residents of Aiken, Beaufort, Berkeley, Dorchester, Horry, and York Counties were born outside the state.

The Great Migration of blacks out of the state from about World War I to the 1960s ended about 1970. The changes brought by the civil rights movement made life in South Carolina more attractive to blacks. The

**DID YOU KNOW?**

**More people live in South Carolina today than were counted in the whole nation in the first census of 1790.**



## Math Skills

Use your math skills to design a bar graph showing the increases of foreign-born residents in our nation from 1960 to a recent year.

## Your Ideas

Today, one of the biggest controversies regarding immigration rests with the four states that border Mexico. What are they? (California, Arizona, New Mexico, and Texas)

However, other states have recently passed bans on illegal immigration. Can you think of reasons why? At this point, children born of illegal immigrants become legal. What is your opinion of that practice? Research stopping illegal immigration. Identify three strategies that you think might work, or should we allow those who come into our country to remain here? Back up your responses.

## Sharpening Your Math Skills

Use your math skills to make a pie chart illustrating the major population groups in South Carolina. Divide the pie into sections representing African Americans, Asians, Native Americans, Hispanics, and Caucasians. Calculate the percentage of the pie each population group represents in the state's total population. Tip: Current census figures can be found at **https://www.census.gov/quickfacts/SC**.

## Notes

## FYI

**In May of 2012, it was announced that, for the first time, minorities (defined as anyone who is not a single-race non-Hispanic white) made up 50.4 percent of the nation's population younger than age one.**

## Sharing Your Ideas

Our Constitution allows each state equal representation in the U.S. Senate and representation based on population in the U.S. House of Representatives. Why do you think the nation's founders set representation up in this manner? What do we gain from having both types of representation in Congress?

## How Do We Stand?

Use the Internet to find out the states that rank below South Carolina in per capita income. What can you infer from the locations of these states?

## ASSESS

## Answers to "Do You Remember?"

1. A **quota** is an official limit on the number or amount of people or things that are allowed. **Affluent** means wealthy or prosperous. **Per capita** means per person.
2. The new immigration law of 1965 encouraged foreigners with certain skills and good education to apply for admission to the United States. It also gave preference to the relatives of people already here, in order to reunite families.
3. The national population grew by 72 percent between 1960 and 2010, but the population of South Carolina roughly doubled.

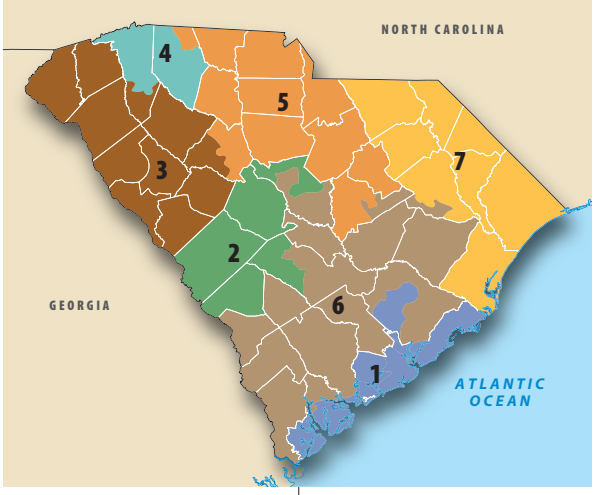


**MAP 41**

**South Carolina's Congressional Districts**

**Map Skill:** In which congressional district do you live?

African American population advanced from 789,041 in 1970 to 1.39 million in 2019. The total population rose in the same period from nearly 2.6 million to over 5.1 million. Another contribution to the strong population growth in the past decades was immigrants who found South Carolina attractive. The percentage of Hispanics increased faster in South Carolina during the first decades of the twenty-first century than in any other state. The Hispanic population rose to 308,923 in 2019, or 6.0 percent of the total population.

The state's growth entitled it to more representation in Congress. The number of members of the House of Representatives has been frozen at 435 for over a century. When populations shift, slower-growing states lose a representative or two; faster-growing states gain one or two. South Carolina gained a 7th representative in 2012. A new congressional district was drawn in the northeastern corner of the state.

As the state's population grew, it looked more like the rest of the nation. The rural parts of the state were losing population and the cities and suburbs were becoming more congested. Census data reveal that South Carolinians on average were becoming more affluent (wealthy, prosperous) in the last several decades. The per capita (per person) income reached $29,426 in 2019, forty-second among the states. Most families had more than one breadwinner, so the median family income was $53,199. Even with the increased income, 13.8 percent of Carolinians lived in poverty, and the unemployment rate was above the national average. On the other hand, a larger percentage of residents of the state owned their own homes in 2020 (72.6 percent) than the average across the nation.

**DO YOU REMEMBER?**

1. Define in sentence form: quota, affluent, per capita.
2. What was the intent of the new immigration law of 1965?
3. How did South Carolina's population growth between 1960 and 2019 compare to that of the United States?



## Speaking Up

**Use the Internet to find the names and addresses of your U.S. representatives and senators. Record your findings. Do the same for your state legislators. When should you contact them, and what should you expect in return? Remember that courtesy and respect are often returned.**

## Notes

# *Of* SPECIAL INTEREST

## South Carolina's Official State Dog: The Boykin Spaniel

By Dr. Russell Lynn Kelley

**The Boykin Spaniel breed had humble origins.** Around the year 1905, a little reddish brown dog was found by a Spartanburg banker, Alexander White, when he was going to church. Mr. White and his family named the dog "Dumpy," because of his small size in relationship to the other dogs in White's hunting kennel. Mr. White was so taken by Dumpy's hunting skill that he wrote his boyhood friend, L. Whitaker Boykin, a well-known landowner, farmer, and trainer of hunting dogs in Kershaw County outside Camden. He asked Boykin if he would train and keep Dumpy. Boykin agreed, and Dumpy was shipped by railroad from Spartanburg through Columbia to Camden. After Mr. Boykin discovered how talented Dumpy was, he sent out word that he wanted to find an equally good female to mate with Dumpy. Such a dog was found in "Singo," a little dog who had been shipped down from the North to hunt, but who was never claimed at the train station in Camden. Singo had been cared for and named by the station's employees.

After the death of Mr. Boykin in 1932, his children, grandchildren, and close friends continued to breed the dogs that had already come to be known as "Boykin Spaniels." These dogs became famous in the South and up the Eastern Seaboard for their great strength and endurance as retrievers and as wonderful family dogs. In order to safeguard the legacy of Mr. Boykin's efforts, his descendants founded the Boykin Spaniel Society in 1977. The American Kennel Club (AKC) has recognized the Boykin Spaniel as a separate breed.

In 1985, the Boykin Spaniel Society succeeded in having this breed declared the official dog of the state

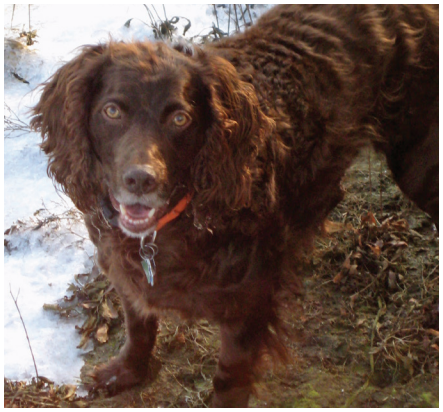

of South Carolina. The General Assembly passed the necessary legislation, and Governor Richard Riley signed the bill into law while several Boykin Spaniels and their owners looked on.

Since 1985, the Boykin Spaniel has been increasingly celebrated in the arts of photography, painting, and sculpture. Both a children's book (*The First Boykin Spaniels: The Story of Dumpy and Singo*) and a longer, instructive book (*The Boykin Spaniel: South Carolina's Dog*) have been published. In addition, a novel has been written in which a Boykin Spaniel is one of the main characters. A vast array of memorabilia (caps, T-shirts, mugs, etc.) is now available with Boykin Spaniel likenesses on them to show how beloved this state symbol has become and how proud the state's residents are of the "little brown dog with big dog spirit."



### Notes

_____

_____

_____

_____

_____

_____

_____

_____

_____

_____

### A Proud Heritage

Look up the history of the Boykin Spaniel along with pictures. Describe the dog and/or draw a picture.

### For Your Information

Here are a few facts about the Boykin Spaniel.

Lifespan: fourteen to sixteen years.

Temperament: eager, companionable, friendly, trainable, energetic, and intelligent.

Height: Male 16–18 inches, Female 14–16 inches.

Colors: liver, brown, chocolate.

### For Your Research

Here are a few questions you can research about the Boykin Spaniel.

In which South Carolina county was he bred? (Camden)

What game is the dog trained to hunt? (ducks and wild turkeys)

What setting would be a good home for the Spaniel?

What three things can you learn about this dog by Googling "Welcome to the Boykin Spaniel Society Camden South Carolina"?

Would you ever like to own one? Why or why not?

### How About You?

Do you have any animals living in your home? If so, write a story about them, choosing several interesting experiences.

Section 2

# The Economy and the Environment

## INTRODUCE

### Outline

A. The New Industries
B. Major Contributors to the Economy
C. Environmental Concerns

### Materials

Textbook, pages 496-501
Student Workbook
174 *Using the Internet: Foreign Investment in South Carolina*
175 *Economic Progress v. Changes in the Environment*
Teacher Tech Website
Lesson Plan
Guided Reading, 16-2
mystatehistory.com
Online Textbook

### Critical Thinking

According to the most recent census figures, manufacturing shipments account for the largest segment of South Carolina's economic production. Second are retail sales (sales direct to the public consumer). Third are wholesale sales (sales direct to other businesses). Fourth are accommodations and food service sales. Talk about industries and businesses in your community that fall into one of these major categories. Which segments of the economy do you think would cause the greatest concerns for the environment and why?

SECTION 2

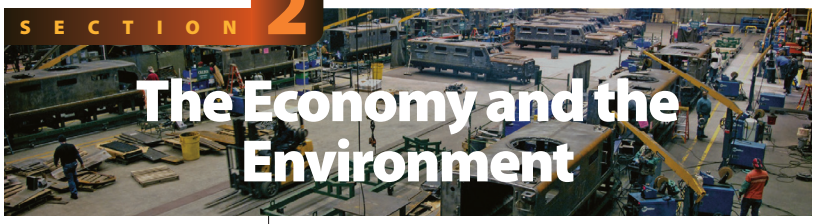

# The Economy and the Environment

**DID YOU KNOW?**

So many foreign companies have clustered along the I-85 corridor between Spartanburg and Greenville that I-85 is often called the *Autobahn,* the name for German superhighways.

**AS YOU READ, LOOK FOR**

- growth in the motor vehicle industry and in tourism, but an overall decrease in manufacturing jobs;
- concerns about pollution caused by over-development and wastes from factories;
- attempts by government and individuals to combat pollution and preserve land from development;
- terms: globalization, multiplier effect, conflict of interest.

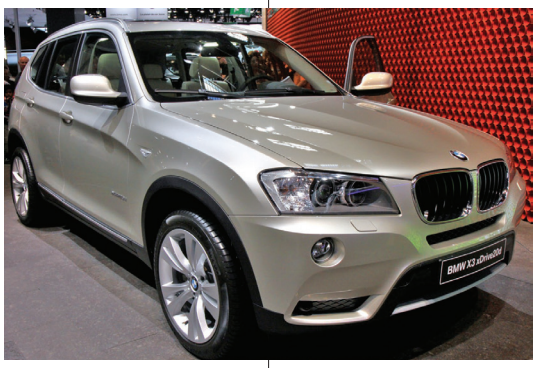


**Above:** The BMW plant in Greer manufactures vehicles like this BMW X3 SUV, which started production in 2010.

**In Chapter Fifteen, we surveyed** the development of the industrial economy in the state in the late twentieth century. A surprising development in the early twenty-first century was the emergence of the motor vehicle industry. Along with the cluster of related industries, cars and trucks became a major driving force in the South Carolina economy. With further economic development and more tourist-related building along the coast, the health of the environment became a great concern.

## The New Industries

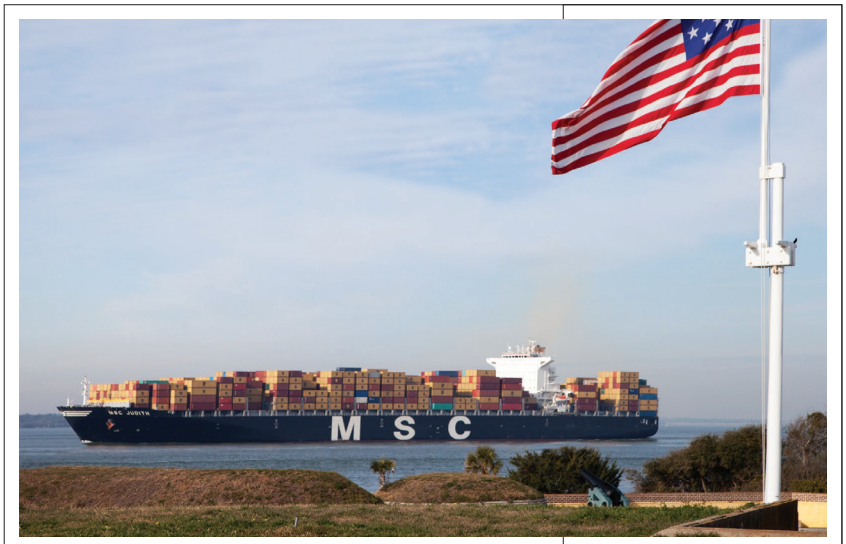

The rise of automobile and related manufacturing started with Michelin, the French tire maker, building several plants during the 1970s. It exploded when BMW, the luxury auto producer, built a plant at Greer in 1994, its first outside Germany. In 2019, South Carolina exported more completed cars to foreign countries than any other state, including the traditional leader, Michigan. South Carolina also exported more tires than any other state. BMW began its operation with 1,200 workers and by 2017 was employ-



### State Standards

**State Standard 5** (T488)

**The student will:**

**8.5.P Analyze the transformation of South Carolina's economy from the Great Depression to its current economic diversification.**

**8.5.CC Analyze the continuities and changes in South Carolina's identity resulting from the civic participation of different individuals and groups of South Carolinians.**

ing over 9,000. That factory has led to many other factories, including the first U.S. Volvo plant, which opened in 2018 in Berkeley County. It also inspired Clemson University to establish a new department of automotive engineering, the International Center for Automotive Research (ICAR).

**Above:** The port of Charleston has connected South Carolina to the global economy for more than three hundred years. This container ship is cruising past Fort Moultrie.

### Globalization

The foreign investments in South Carolina are part of a much larger trend in the world economy called **globalization** (the free flow of business enterprises, capital, goods, labor, and information across national lines). Large worldwide corporations operate in many countries. Nations' economies become more intertwined and more dependent on each other. In a sense, South Carolina's economy has always been globalized because it has always depended on selling rice, cotton, or textiles to much of the world. Our economy has never been self-sufficient. But South Carolina and the world have never before seen the extent of international interchange and dependence on others that has developed since 1960. The free flow of information through the Internet, cell phones, Twitter, and Facebook is symbolic of that globalization.

### The Benefits of the Multiplier Effect

Suddenly, the jobs of many Carolinians depended on automobiles, tires, and auto parts. Not all jobs were directly related to auto manufacturing. Many were service jobs that the factory workers required. There were serv-



## FYI

By 2010, rice, textiles, and cotton did not account for much of the state's import sales. Poultry was South Carolina's top agricultural industry and accounted for the largest percentage of the state's exports to other countries. One of the state's major trading partners is Russia, which imports machinery, aerospace components, chemicals, agricultural products, forest products, frozen hams, and guts and bladders. Russia averaged purchases of $114 million per year from 2008 through 2010 from South Carolina.

## You Have a Friend

Why do you think the new "social media," such as the Internet, Twitter, or Facebook, have caused such a change in the globalization of the state's economy? What are some warning signs of which we need to be aware in social networking?

Teacher Note: Let students know that, increasingly, places of employment are demanding access to your Facebook account as a condition for continuing a job interview. Discuss the types of things already on their accounts that could cause problems. Also make them aware that on May 18, 2012, Facebook went public, which means it will have to earn a profit. Just assume that businesses might be able to access your account and begin inserting ads that reflect your interests. How could this be troublesome?

## FYI

**South Carolina's exports of merchandise to all markets in 2010 totaled $20.3 billion, a sizable chunk of the state's economy. Almost 3,800 companies exported goods from South Carolina locations in 2008.**

## Road Trip: Critical Thinking

**Why have so many automobile and tire makers picked South Carolina for their plants? List at least four reasons the state has attracted so many of these industries in recent years. Tip: Don't forget transportation of goods from plants to consumers in America and abroad.**

## History's Mysteries

Log onto **http://www.flocomuseum.org/featured-objects/mars-bluff-bomb/** or another website and read about the accidental dropping of a bomb at Mars Bluff in Florence County in 1958. What damage was done by the bomb? Did the nuclear core explode? What happened to the crew who dropped the bomb? What did the bomb look like?

## Critical Thinking

What do you think will be the impact on our state if two distinct economies develop: a growing urban area economy and a stagnant rural economy? How might the state's leaders work to balance the state's economic growth in such a situation? Do you have any suggestions?

## Something to Think About

The "outsourcing" of jobs to foreign countries in a tight U.S. economy has been a problem for many states. Do you think it is fair that U.S. companies move manufacturing plants to foreign countries where workers are less expensive? Why or why not? What can U.S. companies and workers do to keep jobs in the U.S.?

## FYI

In 2011, the Force Protection plant in Summerville was sold to General Dynamics, Inc. The sale brought a reduction in the workforce and in the billions it contributed to the state's economy.

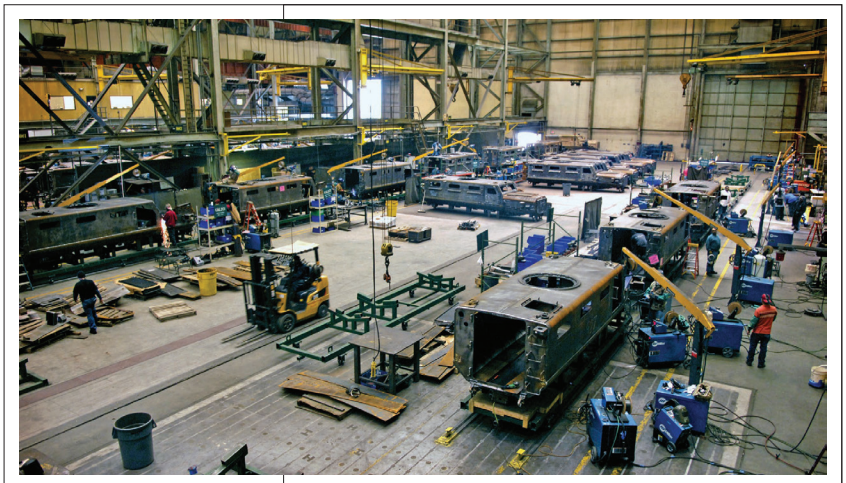

**Above:** The Force Protection plant in Ladson manufactures the Cougar H 4x4 mine-resistant, ambush-protected vehicle.

**DID YOU KNOW?**

The people of Florence County hailed the building of the Roche Pharmaceutical Company in 1991 as the most exciting event since the Air Force accidentally dropped a nuclear bomb in the area in 1958! (The bomb did not explode.)

ers at the restaurants that sprang up, and carpenters to build houses for the new workers. There were lawyers and doctors to take care of the legal and health needs of all those auto workers, waiters, and carpenters. This increased economic activity generated by an industry is called the multiplier effect. When an increase in spending produces an increase in income and consumption greater than the initial amount spent, it is called the **multiplier effect**.

The manufacturing job with the greatest multiplier effect is the building of military vehicles. It is estimated that for every one job in this industry, 4.5 other jobs are generated. Military vehicles have to be heavily armored, especially on the bottom, to withstand the impact of land mines and improvised explosive devices (IEDs). The Force Protection plant in Charleston County has become a major manufacturer of the rebuilt armored vehicles. The motor vehicle cluster of industries employed about 72,000 workers by 2019. It pumps an estimated $29 billion annually into the state's economy.

Related to the automotive cluster is the aircraft industry. Boeing is one of the world's largest manufacturers of aircraft. It makes part of its 787 Dreamliner passenger plane in a facility in North Charleston. Boeing built a second plant at a "north campus" for the final assembly of the Dreamliner. The $750 million factory is the size of twelve football fields and began production in July 2011. The new plant started with one thousand workers. The north campus was expanded in 2014.

### The Problems of Growth

With all the dynamic growth came some puzzling problems. Most of the growth is clustered in the urban areas of a few counties. The state is in



## Notes

danger of developing two economies. Fifteen metro area counties are growing and their per capita income is moving up toward the national average. Thirty-one rural counties have slow growth and stagnant incomes.

Another puzzling problem is the fact that, even with the exciting new developments, there are fewer jobs in manufacturing in our state. In 1990, 353,000 South Carolina workers took home paychecks from manufacturing jobs. In 2019, only 256,000 worked in jobs that actually produced goods. There were two reasons for this: advanced machinery replaced many workers, and many companies moved manufacturing to countries where workers were less expensive. After a century of dominance, South Carolina's textile industry was in steady decline. New industries had taken up only part of the slack.

## Major Contributors to the Economy

One constant in the state's economy since World War II has been the contribution of the military. Even the end of the Cold War in 1991 barely slowed the flow of federal money into the state for military bases. In 2017, with eight major military installations and numerous facilities, the military boosted South Carolina's economy by about $24.1 billion annually.

Tourism added about $22.6 billion into South Carolina's economy in 2017. Catering to tourists is the biggest industry in the coastal region. In 2019, a leading national travel magazine cited Charleston as the top tourist city in America, surpassing other southern cities like New Orleans, Savannah, and Nashville. Though the coast draws the most tourists, other areas with

**DID YOU KNOW?**

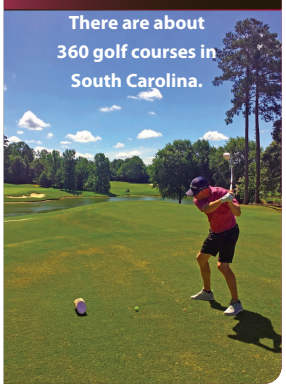


**Below: The military has always been important to the state's economy. This C-130 Hercules at the South Carolina Technology and Aviation Center in Greenville is being filled with water to train pilots for fighting forest fires.**

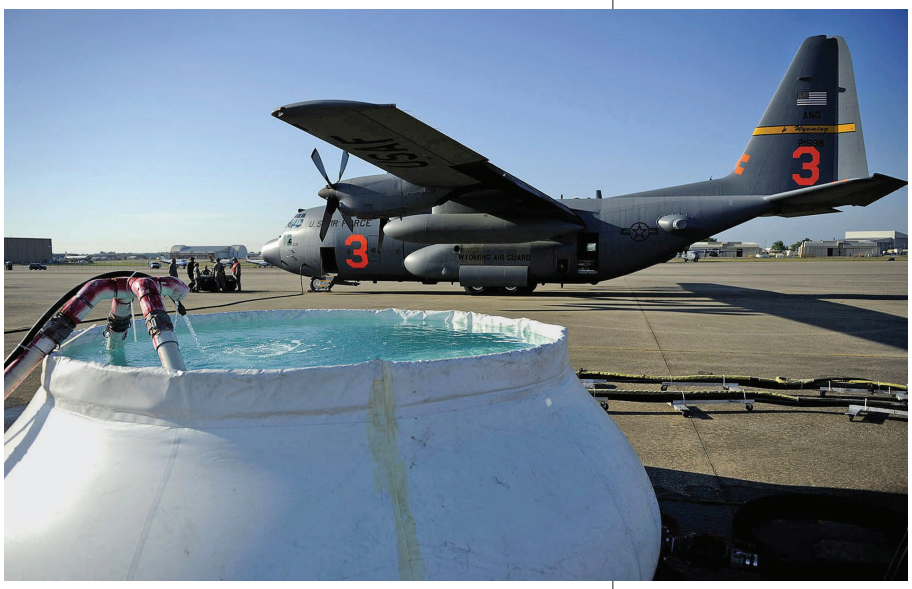



## Map Skills

There are eight U.S. military bases in South Carolina, plus the South Carolina State Guard base. Mark these eight bases on a blank map of the state. How do these bases contribute to the local economies of the areas where they are located? How do they drain resources from these local areas? Tip: Think about the construction and service industries, and small stores that serve the large number of military personnel living at each base. Think about new schools, streets, neighborhoods, and fire and police protection required for the military families near each base.

## A Perfect Location

How do you think an area can attract tourists to improve its economy? Log onto **www.sciway.net/tourism/** and read about the different tourist attractions in our state. What could your community add to attract more tourists? What would be the benefit of attracting more tourists? What are the disadvantages to local neighborhoods when tourism expands?

## Fore!

Google "Golf Course Employment" on the Internet. What types of jobs are available in the state because of the large number of golf courses? Are there any jobs that would appeal to you? Why or why not?

## Notes

## How Close Is Close Enough?

All along the Atlantic coast, developers and preservationists have fought over the balance between too much building on the shores and in the salt marshes and a balance that will protect marine life and fish-breeding areas. Do you think the owner of a piece of land has the right to develop that land however he or she wants, or should the rights of the environment be a factor in granting development rights? Research this problem with your classmates and debate the issue. Find proof or evidence to support your points for the debate.

## FYI

South Carolina already stores more nuclear waste than any other state, except for Illinois and Pennsylvania. Using your knowledge of geography, and realizing that water resources are essential to the storage of nuclear waste, why do you think South Carolina is so important in the storage of nuclear waste? What natural resources other than water would be important in the storage of nuclear waste?

## FYI

In politics, finding a middle ground between two different points of view is known as the "art of the compromise." How can a state's leaders protect the environment while still attracting new industries that will bring jobs and taxes to the local economy?

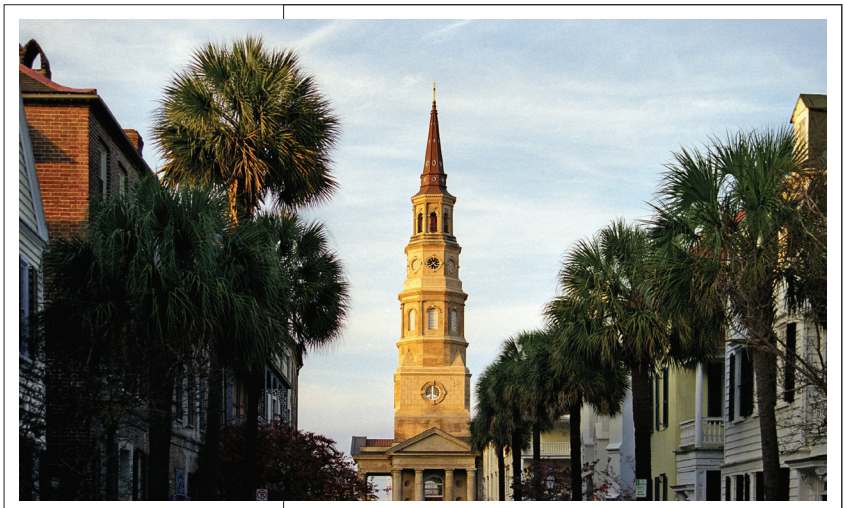

**DID YOU KNOW?**

**One travel magazine called Charleston (home of St. Philip's Church, above) the friendliest city in America. Over seven million tourists visit the city annually.**

plentiful water, lakes, and rivers also attract many visitors. Boating, fishing, and hunting are top sports in the rural sections of the state.

### Environmental Concerns

The development of tourism and growth of manufacturing are essential to our economy. However, they raise concerns about their long-term effects on our state's land, water, and air quality. Building hotels and condominiums too close to the seashore hastens beach erosion. Great concentrations of people, housing, and automobiles contribute to pollution of water, air, and salt marshes, the essential breeding grounds of much sea life. Clearly, a balance has to be found between no development and overdevelopment.

Chemical and nuclear wastes are of great concern because of their threat to human health. They are known as toxic wastes because of their poisonous nature. Many chemical factories have left dangerous conditions that will have to be cleaned up. Nuclear wastes are radioactive for thousands of years, which make them dangerous to human health. Safe storage is a necessity, and scientists have not yet figured out suitable permanent arrangements. Solving this problem is especially important to South Carolina because we receive and store more than our share of the nation's nuclear wastes.

### Agencies Protecting Our Environment

One of the purposes of the government is to protect the people. The main federal agency combating pollution is the Environmental Protection Agency (EPA). In South Carolina, the key regulatory agency is the South



## Critical Thinking

**Finding a balance between environmental protection concerns and industrial growth concerns is a problem for more than just a state governor. Who else is responsible for dealing with these problems? How and why? What role do local political and civic leaders have? What role does the legislature have?**

## Notes

Carolina Department of Health and Environmental Control (DHEC). Its mission is to regulate the quality of air, water, and waste disposal in the public's interest.

Politicians who run state government are often faced with a **conflict of interest** (loyalty to two goals or interests that are competing). The governor, for example, appoints and oversees the DHEC regulators whose job it is to protect the environment and public health. The governor is also expected to persuade corporations to build factories here rather than in Georgia or Illinois. The corporations will want as few regulations and restrictions as they can possibly get. Will the governor be tough in enforcing antipollution rules to protect public health and the environment? Or will the governor minimize the regulations in order to attract corporations to create the new jobs so desperately needed?

### Land Conservation

Land conservation is attracting more attention as urban growth takes over more of the state's land. People recognize the need to preserve open spaces and land for parks, even within cities. Some land needs to be conserved permanently so it can never be used for factories, housing developments, or shopping malls. This need especially applies to land that is of historical or ecological significance, such as battlefields or wetlands, and land that is exceptionally beautiful.

Both government and private individuals have become active in land conservation. Individuals have joined in forming land trusts for that purpose. Land trusts might buy the land or make a legal arrangement with a landowner, called an easement. An easement can conserve the land from development forever. Hundreds of land trusts have been formed across the United States. There are several dozen in South Carolina. The state government formed a Conservation Bank in 2004 to help conserve land. The legislature allocates money so the state can buy land or place it under easement. This will "preserve the opportunities of future generations to … benefit from these outstanding natural and historical sites."

**DO YOU REMEMBER?**

1. Define in sentence form: globalization, multiplier effect, conflict of interest.
2. Why could we say that South Carolina is in danger of developing two economies?
3. What are some of the measures individuals and the state have taken to preserve land in South Carolina?

**WHAT DO YOU THINK?**

If you were governor, which do you think you would emphasize most, the protection of the environment for the long term or the creation of jobs for the short term?

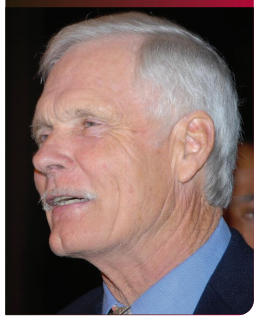

**DID YOU KNOW?**

Ted Turner, creator of CNN and Turner Broadcasting, is the second-largest private landowner in the United States. In 2017, he sold St. Phillips Island near Hilton Head, which had been his family beach retreat, to the State of South Carolina for a fraction of its appraised value. It is now part of Hunting Island State Park.

## ASSESS

### Answers to "Do You Remember?"

1. **Globalization** is the free flow of business enterprises, capital, goods, labor, and information across national lines. The **multiplier effect** is a situation when an increase in spending produces an increase in income and consumption greater than the initial amount spent. A **conflict of interest** is loyalty to two goals or interests that are competing.
2. We are in danger of developing two economies because most of our state's economic growth is clustered in the urban areas of a few counties. Fifteen metro area counties are growing and their per capita income is moving up toward the national average. Thirty-one rural counties have slow growth and stagnant incomes.
3. Individuals have joined in forming land trusts to preserve land. These trusts might buy land or make a legal arrangement with a landowner (an easement) that can conserve the land from development forever. There are several dozen land trusts in South Carolina. The state government formed a Conservation Bank in 2004 to help conserve land. The legislature allocates money so the state can buy land or place it under easement.

### Using Technology

**Find the map of South Carolina at https://www.findalandtrust.org/states/southcarolina45 . By clicking on individual counties, you can see the local, state, or national land trusts in that county. Try it. Select your own county first. If you have a land trust, did you know it was there? What does it accomplish?**

### FYI

**Ted Turner was one of the first Georgia businessmen to forbid the hiring of any employees who smoked.**

## Section 3

# The Political Scene: 1980-2020

## INTRODUCE

### Outline

A. National Politics
B. South Carolina Politics
C. Reduction in State Services

### Materials

Textbook, pages 502-509
Student Workbook
176 *Timeline of Events of September 11, 2001*
177 *Modern Politicians*
Teacher Tech Website
Lesson Plan
Guided Reading, 16-3
mystatehistory.com
Online Textbook

### Multidisciplinary Activity: Art

"Liberal" and "conservative" are two terms you hear about often in the news. Prepare an editorial cartoon favoring either liberals or conservatives on any of the major issues facing our state (e.g., protection of the environment, growth of the economy, changes in immigration policies, population growth, etc.).

### FYI

The Soviet Union and its Eastern European satellite states, known as the Eastern Bloc, collapsed in 1991 due to economic troubles, as well as foreign and domestic political unrest. While Cold War spending impacted the economic troubles of the Soviet Union, such spending alone did not cause the fall of the empire.

SECTION 3

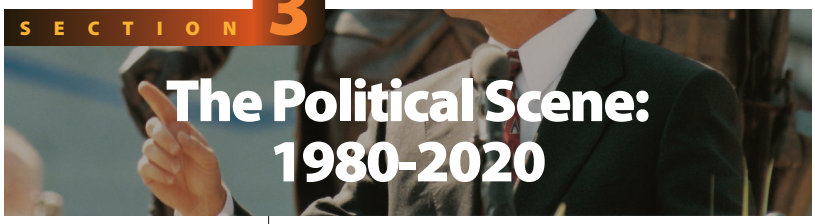

# The Political Scene: 1980-2020

**DID YOU KNOW?**

The terms "right" and "left" come from the era of the French Revolution in the 1790s. The more conservative members of the National Assembly who wanted to restore order and slow reforms happened to sit on the right side of the chamber. The more liberal and radical members who wanted to carry reforms further sat on the left.

**AS YOU READ, LOOK FOR**

- a shift to the "right" in national and state politics;
- U.S. involvement in wars in Kuwait, Afghanistan, and Iraq;
- consequences of the Great Recession;
- successes and setbacks of Governors Riley, Campbell, Beasley, Hodges, Sanford, Haley, and McMaster;
- how the Confederate flag controversy was compromised;
- reasons for a decline in state services;
- terms: weapons of mass destruction (WMD), Great Recession, Education Improvement Act (EIA), voucher.

**From 1981 to recent years, Republicans and Democrats were rather** even in their ability to exercise power in South Carolina. More recently, Republicans have controlled most of the reins of power. The Republican Party is the more conservative, but there are conservatives and liberals in both parties. We often call the move to more conservative policies a shift to the "right."

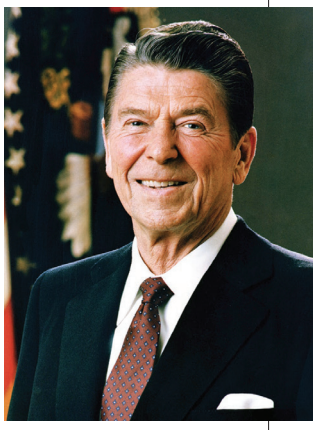

## National Politics

The shift to the right was given a great push by a popular and persuasive Republican president, Ronald Reagan. Reagan argued that the liberals had taken the government too far "left," with its regulation of business, its welfare programs for the poor, and its taxation of the American people. He made cuts in federal funding for schools, health, housing, the environment, food stamps, and the arts. Reagan managed to keep tax growth under control. However, he insisted on great increases in defense spending, which tripled the national debt during the decade. Our opponent in the Cold War, the Soviet Union, was driven into bankruptcy and ruin by inefficiency, corruption, and trying to match American spending on defense. The communist empire fell apart in 1991, and the Cold War was over.



### State Standards

**State Standard 5** (T488)

**The student will:**

**8.5.CE Analyze the factors contributing to the shifts in the political party platforms between 1946–1972.**

**8.5.CX Analyze the correlation between the Modern Civil Rights Movement in South Carolina and the U.S.**

**8.5.CC Analyze the continuities and changes in South Carolina's identity resulting from the civic participation of different individuals and groups of South Carolinians.**

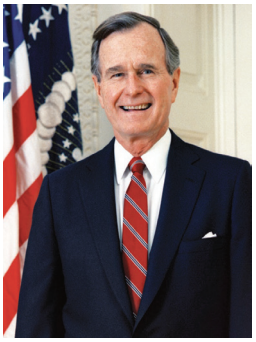

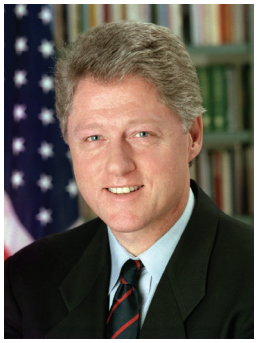

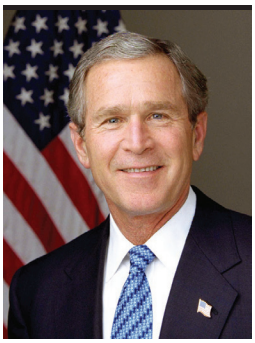

The end of the Cold War did not mean the end of challenges in the world for the United States. America felt her interests were threatened in 1990, when Iraq invaded and occupied her oil-rich neighbor, Kuwait. President George H. W. Bush sent in over a half-million troops and quickly liberated Kuwait in what was called the Gulf War. (Both Iraq and Kuwait are on the Persian Gulf.) As the only superpower left in the world, America felt responsible for righting some of the wrongs in the world. That was especially true if they affected our economic interests, such as access to oil.

Perhaps the most important domestic change Presidents Reagan and Bush made was in reshaping the courts through their appointment of judges. During their twelve years in office, they were able to appoint 65 percent of federal judges. The new judges assisted the conservative shift in the country by their rulings in civil rights and civil liberty cases.

Arkansas Governor Bill Clinton won the presidency in 1992, and returned the Democrats to power. But Clinton had to steer a more center-of-the-road policy in order to be effective. In the congressional elections of 1994, Republicans won control of both houses of Congress for the first time in forty years. Politics became much more *partisan* (strongly supporting a party, cause, or person), and politicians were much less willing to compromise. The fierce partisanship is still part of our national politics.

Clinton and the Congress, however, were able to cooperate in making new trade agreements that contributed to the process of globalization. They made changes in the welfare system, removing many people from the welfare rolls even as poverty was increasing. One in seven Americans fell below the poverty line. In the last year of Clinton's administration, the federal budget ran a surplus for the first time in several decades.

George W. Bush, son of the previous President Bush, won the presidency in 2000. It was the most controversial election since the disputed election of 1876, and was decided by the U.S. Supreme Court. Bush was still new in the White House when terrorists struck on September 11, 2001, killing

**Opposite page, below: The skills Ronald Reagan developed over a long career as a Hollywood actor led to his nickname, "the Great Communicator." Top left: After serving two terms as vice president under Ronald Reagan, George H. W. Bush was elected president in 1988. Top middle: Bill Clinton's two terms as president resulted in the first budget surplus in many years. Top right: President George W. Bush ordered the invasion of Iraq in 2003.**



## Whose Responsibility?

Many newspaper writers call America the "world's policeman" because we often use our military superpower status to become involved in problems in other countries, such as civil rebellions, dictatorships where civilians are killed, denials of human rights, etc. Do you think our military power means that we should act as the "policeman for the world"? Why or why not?

## The Art of Compromise

What does it mean when partisanship is so strong that politicians are unwilling to compromise? Does anything get done? Does anyone actually "win" or "lose" in such a partisan environment? Within your classroom, if partisan behavior caused a split, how could you resolve the problems to reach agreement on issues?

## Using Technology

Google "Poverty Line" on the Internet and you will find the definition is not precise. Poverty guidelines for the years since 1982 and other historical information appear on the web page "Poverty Guidelines, Research, and Measurement" of the Office of the Assistant Secretary for Planning and Evaluation in the U.S. Department of Health and Human Services. In 2020, the base poverty line in the forty-eight contiguous states was $12,760 for a single person and $26,200 for a family of four.

## Notes

## FYI

**Following the Reagan-Bush years, President Bill Clinton had the opportunity to appoint federal judges to offset the conservative swing caused by the appointments of Reagan and Bush. Clinton focused on appointing women and minorities to the federal bench.**

## Critical Thinking

What do you think the politicians mean when they say a business is "too big to fail"? What would have happened if a major U.S. business, such as General Motors, had been allowed to fail? What happens in a local economy when a business closes? Tip: Think of that "multiplier effect" you read about earlier in the chapter. More happens than just the closing of the doors on one business.

## A Special Home

Research the U.S. Capitol and White House. Identify ten aspects of each building that you find interesting.

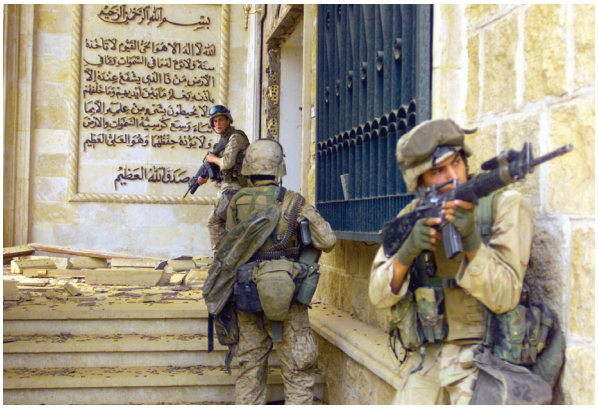

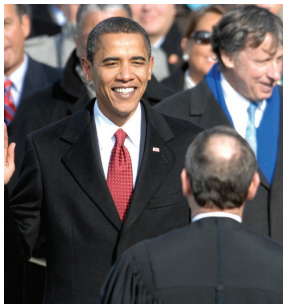

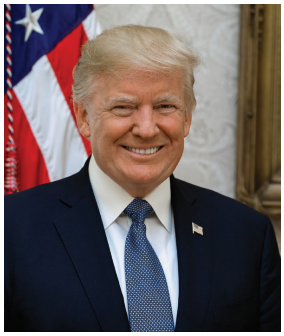

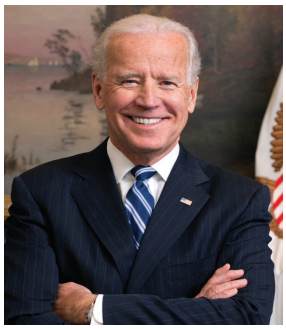

**Right:** During the invasion, U.S. Marines entered one of Iraqi dictator Saddam Hussein's palaces. **Top:** Barack Obama was inaugurated as the first black president in 2009. **Middle:** Donald Trump was elected as 45th president in 2016. **Below:** Joe Biden was elected as the 46th president in 2020.

nearly three thousand American citizens. The terrorists were traced to Afghanistan, so American troops invaded that country. This began the longest war in American history.

The Bush administration claimed that Iraq was supporting the terrorists and was hiding **weapons of mass destruction (WMD)** (nuclear or biological weapons designed to kill large numbers of people), so the United States invaded Iraq in 2003. The government of Saddam Hussein was overthrown and he was captured and executed. But the war continued. American combat troops left Iraq in December 2011, but the Afghan War continued with NATO assistance. The United States' involvement in the Middle East has required hundreds of thousands of troops and thousands of casualties. The expense has been enormous, yet taxes were lowered rather than raised as they normally are in times of war. The national debt rose from $5.67 trillion in 2000 to over $26 trillion in 2020.

More than 10,000 South Carolina National Guard men and women have been called up to serve in the wars in Afghanistan and Iraq. Nearly 400,000 soldiers from all over the country have gone through basic infantry training at Columbia's Fort Jackson in preparation for service in the Middle East.

In 2007, the economy crashed into the **Great Recession**—the sharpest recession since the Great Depression of the 1930s. A plunge into a more severe depression was apparently avoided by government intervention by both the Bush administration and the administration of President Barack Obama. Both poured hundreds of billions of dollars into saving banks and huge corporations that were considered "too big to fail." Allowing failure seemed certain to bring down many other businesses. During the Great Recession, the unemployment rate for white Americans stood at 8 percent. The rate for black Americans was about 16 percent.

The presidential election of 2008 was one of the most significant in American history because an African American, Barack Obama, was



## Notes

elected president. Obama, a Democrat, won a second term in 2012. In 2016, Donald J. Trump, a Republican who had never served as an elected official, was elected president. In 2020, Democrats Joseph R. Biden and Kamala Harris were elected president and vice president. Harris is the first woman, African American, and Asian American, to hold that office.

## South Carolina Politics

South Carolina was always more conservative than the United States as a whole. As the nation shifted toward more conservative politics in the decades after 1980, South Carolina, after 1987, moved even farther to the right.

### Richard W. Riley

During most of the 1980s, popular Democratic governor Richard W. Riley kept the state on a moderate or center-of-the-road path, advancing racial harmony, and working for educational reform. He proposed a one-cent sales tax increase to fund improvements in the schools. He wanted merit pay for teachers, longer school days, and more accountability for schools. Receiving a chilly reception from the General Assembly, Riley demonstrated how a governor can use persuasion and persistence to be effective in governing. He held forums across the state, collecting ideas and convincing people of the urgency for educational reform. Gradually he built support at the grass roots and with business leaders. Under pressure from the public, the legislature passed the **Education Improvement Act (EIA)** in 1984. The reforms were recognized across the nation as a major step forward for South Carolina's schools. Riley's effectiveness in educational reform resulted in his serving as President Bill Clinton's secretary of education from 1993 to 2001.

Riley strengthened the governor's office by pushing through a constitutional amendment allowing governors to serve two terms. And he became the first governor to serve two four-year terms. He also worked for judicial reform in the state, helping move from a jumble of confusing courts to a unitary court system under the control of the chief justice of the state Supreme Court. Just as important, he helped make the courts less political by pushing the legislature to adopt merit selection of judges. Riley was active in getting limitations on dumping nuclear waste in South Carolina. He arranged a regional agreement that other states would begin storing some nuclear waste.

### Carroll A. Campbell Jr.

The successor to Riley in 1987, Carroll A. Campbell Jr., was also a very active governor who strengthened the office. He was a strongly partisan Republican who effectively used the office to build his party in the state. Early

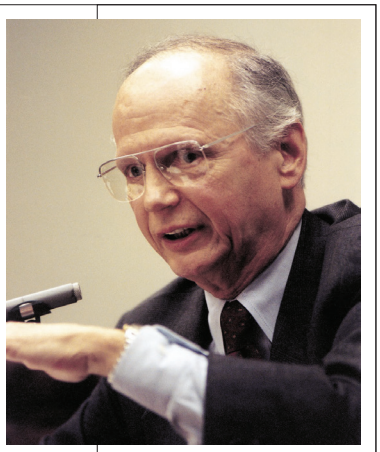

**Above:** Richard W. Riley, a Democrat, increased the power of the governor by removing the one-term limit. He was an education reformer, and served eight years as secretary of education in the Clinton administration.



## Research and Report

Go online and find out more about the goals of the Education Improvement Act. Also ask teachers in your school if they think the EIA has been a success. What other education improvements need to be made to prepare students for the challenges of the twenty-first century?

## How Long?

The Constitution of South Carolina limits governors to serving two consecutive terms. Does this mean that a person can only serve eight years as governor of our state? Why or why not? Do you think it is good to limit the number of times an elected official, such as a governor, can serve in office? Why or why not?

## Every Resident Remembers

Google "Hurricane Hugo" and review the impact that the hurricane had on our state. Go to the state climatology offices at **https://www.dnr.sc.gov/climate/sco/hurricanes/** and examine the hurricanes from 2000 to the present. What were the major storms suffered by the state? What are some of the most damaging effects of a hurricane striking the South Carolina coastline?

## Notes

## Critical Thinking

**Why do you think a governor might run into opposition from the General Assembly when calling for great reforms in areas such as education? Tip: Remember there is only so much money for a state to spend, and different people have different priorities.**

## Multidisciplinary Activity: Art

Research the backgrounds of the three Nobel Prize winners born in South Carolina, and prepare a mobile depicting their lives and accomplishments.

## Critical Thinking

What does it mean when a political party gains "control" over a state or federal House of Representatives or Senate? What would be the advantages and disadvantages to one political party controlling the House or Senate?

## Multidisciplinary Activity: Art

Use your research skills to learn more about the lives of Jean Toal and Ernest A. Finney Jr. Prepare a poster to demonstrate their profiles and accomplishments for your classmates.

## Think It Over

Although many states have state lotteries for education, there is still strong opposition to having a lottery from those who call it "legal gambling." Do you favor or oppose a state-sponsored lottery? Why?

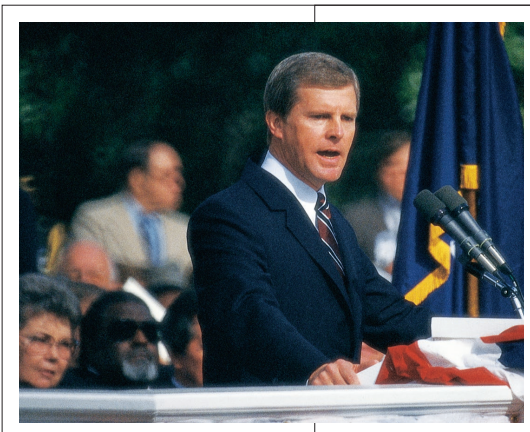

**Above:** Governor Carroll A. Campbell Jr., a Republican, streamlined South Carolina's executive branch, by combining executive agencies.

**DID YOU KNOW?**

**Three Nobel Prize winners have been born in South Carolina. Greenville native Charles H. Townes won the 1964 physics prize for work in lasers. Sumter native Joseph L. Goldstein won the 1985 physiology or medicine prize for work in cholesterol. Charleston native Robert F. Furchgott received the 1998 physiology or medicine prize for discoveries about the cardiovascular system. Also, North Carolina native Kary B. Mullis, who spent his teen years in Columbia, won the 1993 chemistry prize for work in DNA.**

in his term, he faced the challenge of Hurricane Hugo and proved to be an able crisis manager. Another crisis that broke in 1990 was a major scandal in the legislature. The FBI conducted a *sting operation* (a deceptive or undercover operation designed to catch wrongdoers). It resulted in seventeen legislators and seven lobbyists being convicted for bribery, *extortion* (getting something from a person by threats or force), or drug use. The General Assembly was shamed into passing ethics legislation that regulated campaign contributions and cut down sharply on the money that lobbyists could spend on legislators. The idea was to prevent special interest groups from using money to influence lawmakers' votes. The legislation was among the toughest of any state, but special interest influence over legislators is still a problem.

Governor Campbell pushed for reform in the structure of the government. Traditionally, the 145 executive agencies ran almost independently under their own boards. In 1993, the legislature authorized the governor to consolidate 76 of these state agencies into 13 cabinet-level departments that he would control. But the executive continues to be limited by the fact that 7 heads of other departments are still independently elected. And the General Assembly is still the most powerful of the three "equal" branches of state government.

During Campbell's two terms as governor, the Republican Party became much more powerful in state government. As a result of the election of 1994, the Republican Party gained control of the South Carolina House of Representatives for the first time since Reconstruction.

In the meantime, the South Carolina Supreme Court was getting a new look. In 1985, the General Assembly elected the first African American justice, Ernest A. Finney Jr. He had been a leading civil rights lawyer before being elected to the legislature, and then to the court. Finney was elevated to chief justice in 1994. In 1988, the legislature elected Representative Jean Toal as the first woman justice of the court. It was a new millennium (2000) when she was elected chief justice.

### David M. Beasley and the Confederate Flag Controversy

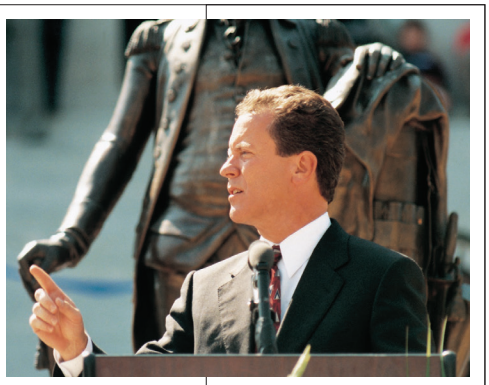

David M. Beasley, another Republican, succeeded Campbell and successfully continued Campbell's vigorous campaign to bring new businesses into the state. He succeeded in getting business and property taxes lowered. He became more closely associated with the "Christian right," which was becoming a more powerful force in the nation and the state. Christian con-



## Notes

servatives wanted prayer and religious education in the schools, state grants to students attending private schools, and antiabortion laws. They also supported the death penalty and denounced homosexuality.

Beasley was well positioned to seek a second term except for two things. First, he faced a revitalized Democratic Party backed with large amounts of money from those favoring a state lottery. Second, he had suggested the removal of the Confederate flag from atop the State House dome, where it had flown since 1962. He claimed it was bad for business and bad for racial harmony. Governor Beasley learned of the racial conflicts that lay just beneath the surface and the anger those conflicts generated. Blacks saw the flag as a symbol of the South's determination to defend nineteenth-century slavery and to uphold twentieth-century white supremacy. Many whites saw the flag as a symbol of a proud southern heritage for which their ancestors had fought bravely.

The emotional struggle over the Confederate flag's position of prominence lasted long after it had played a role in Beasley's defeat for reelection in 1998. Numerous marches and demonstrations demanded the flag's removal. Other demonstrations demanded the flag stay where it was. On the Martin Luther King holiday in January 2000, some 46,000 marchers, black and white, rallied at the State House advocating removal. In the spring, Mayor Joe Riley of Charleston led a five-day march from his city to Columbia to impress upon the legislature that the flag must come down. Senator Strom Thurmond, the state Chamber of Commerce, and many business leaders urged the legislature to take action. The NAACP called for boycotts by national conventions and businesses. Finally a compromise was reached. The flag was removed from the dome and placed near the Confederate monument in front of the State House on July 1, 2000. Like many compromises, it did not suit many people on either side of the controversy.

While the flag controversy raged, the legislature voted to construct an African American history monument in a prominent place on the State House grounds. The memorial depicts the horrors of slavery, the fight for emancipation, the civil rights struggle, and the contributions of black people to the state and the nation. It is the first such monument on any state house grounds in America.

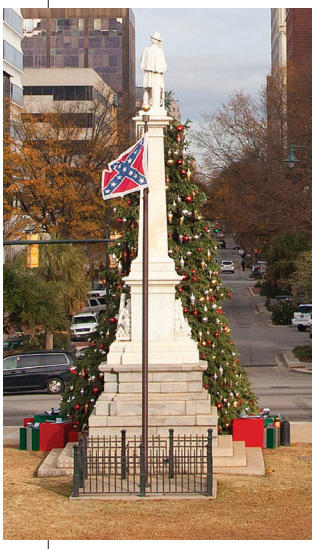

**Above:** The Confederate flag controversy ruined David Beasley's hopes for a second term. **Below:** The flag flew near the Confederate Memorial until it was removed in 2015.

## A Memorial to the Past

Google the "State House of South Carolina" and examine the African American history monument on the State House grounds. Find out how much the memorial cost, how the memorial was paid for, and what the memorial represents to the people of the state.

## Notes

## Critical Thinking

The use of vouchers to fund private schools is a big issue for many states in a time when public education takes a big chunk of the states' budgets. Do you favor using state funds only for public schools, or do you favor using state funds for vouchers to support private schools? Why or why not?

## A Third Party?

Google the term "Tea Party" on the Internet. What does the Tea Party stand for? How is it different from the regular Republican Party and the regular Democratic Party? What is the status of the Tea Party movement today? Is it still as popular as it was in 2009 when it was founded?

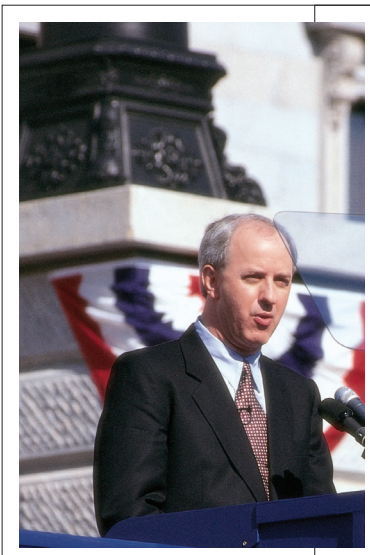

### James H. Hodges

Democratic Governor James H. Hodges, beginning in 1999, worked for the flag's removal and tried to improve education in the state. He initiated First Steps, a program to help more students be prepared for first grade. He convinced the General Assembly to increase spending on school construction and teacher pay, even at a time of economic slowdown and tax cuts by the Republican legislature. Hodges followed through on his plan to set up a state-run lottery, with the profits going to education. The lottery has produced hundreds of millions of dollars, but most of it has not gone to K-12 schools, but rather to higher education. Though Hodges had succeeded with the lottery and his education initiatives, the economic slowdown hurt his reelection chances. He was defeated in 2002 by Republican Mark Sanford, a former congressman.

### Mark Sanford

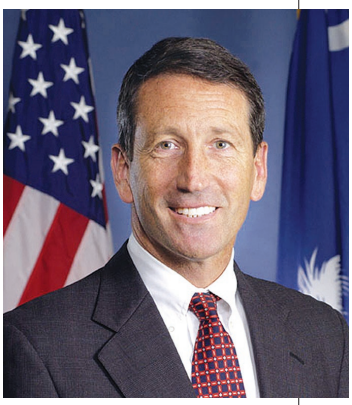

Mark Sanford was so conservative he even had trouble working with the Republican-controlled General Assembly. He was committed to reducing taxes and severely limiting government. He believed that private enterprise could solve most social problems if businesses were free from government restraints so they could operate profitably. He strongly advocated providing a $2,500 **voucher** (a coupon issued to parents to help fund a child's private education) per child to help families send children to private rather than public schools. He vetoed many budget appropriations, but the legislature overrode most of the vetoes. Despite this gridlock, Sanford was reelected in 2006, and the conflict with his fellow Republicans in the legislature continued.

Sanford was upset by the government activism of Presidents Bush and Obama in the recession that began in 2007, and he spoke out loudly about it. He even refused to accept some of the federal money sent to South Carolina to stimulate the economy—until the South Carolina Supreme Court forced him to accept it. Some of the most conservative people in the country began to take notice, and rumors began that he might run for president in 2012. However, in the summer of 2009, news reports revealed that he was neglecting his duties as governor. Upon further investigation, the Ethics Commission charged him with thirty-seven ethical violations, including improper use of government funds. The legislature *censured* (reprimanded) the governor, but would not impeach him, so he served out his term.

**Above:** Governor James Hodges started the state lottery to fund education. **Below:** Mark Sanford's final term was marred by scandal.

### Nimrata "Nikki" Randhawa Haley

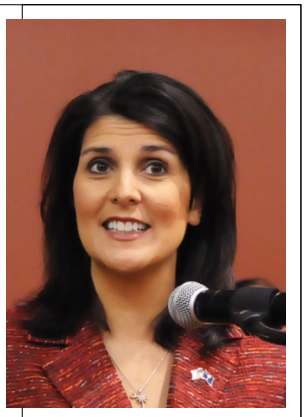

South Carolina recently achieved another milestone in its journey from the tradition of total political control by white males. The state elected its first woman and first minority governor in 2010. Nimrata "Nikki" Randhawa



## Notes

Haley, a Republican businesswoman, was born of immigrant parents from India. She served two terms in the state House of Representatives as a close ally of Governor Sanford before she was elected governor. Nikki Haley ran as a staunch fiscal conservative and won the support of the "Tea Party," a national movement for reducing taxes and the size of government. She is only the second Indian American elected governor in the country. Haley was reelected governor in 2014. After the mass shooting at Emanuel AME Church in 2015, she signed a bill removing the Confederate flag from the State House grounds. She resigned her office in 2017 to become U.S. ambassador to the United Nations.

### Henry McMaster

When Nikki Haley resigned in January 2017, Lieutenant Governor Henry McMaster succeeded her as governor. He was elected to a full term in 2018 and will be eligible to seek a second full term in 2022.

### Reduction in State Services

In recent years, state services have felt a financial pinch. The causes are the emphasis on limited government, lower property taxes, and reduced sales tax collection during the Great Recession. Schools have suffered cutbacks, requiring layoffs of some teachers and other personnel. The reductions threaten the important educational gains made in the last few decades. Beyond the schools, other services have been reduced. The Department of Social Services reduced its inspections of day care centers for safety and cleanliness and made deep cuts in spending for Medicaid, the health program for low-income residents. It reduced monthly temporary assistance payments to single parents from $270 to $216. That is one of the lowest in the nation. Less state assistance to local governments has hurt emergency services such as police, fire, and ambulance. Every job lost in state and local government adds to the national problem of unemployment and declining income.

Everyone hopes the national and state economies will improve and the pressure on budgets and services will get some relief. But the question for citizens will remain: What services do we want and what services are we willing to pay for?

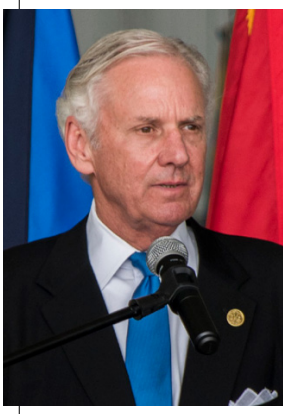

**Top:** Nimrata "Nikki" Randhawa Haley, elected in 2010, was the first woman, and first member of a minority group, to serve as governor of South Carolina. **Above:** Henry McMaster became governor after Nikki Haley resigned in 2017, and he was elected for a full term in 2018.

**DO YOU REMEMBER?**

1. Define in sentence form: weapons of mass destruction (WMD), Great Recession, voucher.
2. Who was the first South Carolina governor to serve two four-year terms?
3. When was the Confederate flag removed from the State House dome, and where was it then placed?



## Your Ideas: Learning Teams

Reread the section on Reduction in State Services. Talk about what those services mean to the lives of citizens in your community. Working in groups, rank order the services in terms of their importance to your own community. Share your decision making in a chart or illustration with your classmates. Why did your team rank some services as more important than others? How did your team reach agreement, or consensus, on where services were ranked from most to least important in difficult economic times?

## ASSESS

### Answers to "Do You Remember?"

1. **Weapons of mass destruction (WMD)** are nuclear or biological weapons designed to kill large numbers of people. The **Great Recession** began in 2007 and is the U.S. economy's sharpest recession since the Great Depression of the 1930s. A **voucher** is a coupon issued to parents to help fund a child's private education.
2. Richard Riley was the first governor to serve two four-year terms.
3. The Confederate flag was removed from the State House dome on July 1, 2000, and placed near the Confederate monument in front of the State House. In 2015, the flag was removed from the State House grounds.

## Notes

Section 4

# The Broader Culture

## INTRODUCE

### Outline

A. Expanding Cultural Opportunities
B. Religion
C. Women in South Carolina and the United States
D. Race Relations

### Materials

Textbook, pages 510-517
Student Workbook
178 *What's in the News?*
179 *Planning for the Future*
180 *South Carolina from A to Z*
Teacher Tech Website
Lesson Plan
Guided Reading, 16-4
mystatehistory.com
Online Textbook

### Using Technology

Use your Internet search skills to learn about Happy, the tiger who lived for a while at a Columbia car wash. Why was the tiger so perfect for that particular car wash? How did Happy help in the development of Columbia's zoo?

SECTION 4

# The Broader Culture

**HAVE YOU SEEN...**

the State Museum in Columbia? Housed in the former Columbia Mill building, it has marvelous exhibits of history, natural history, art, science, and technology.

**AS YOU READ, LOOK FOR**

- expanding cultural opportunities in South Carolina;
- how religion has influenced different people in different ways;
- the rise of women in fields of religion, politics, and higher education;
- advances in race relations;
- terms: culture, popular culture, Spoleto Festival USA.

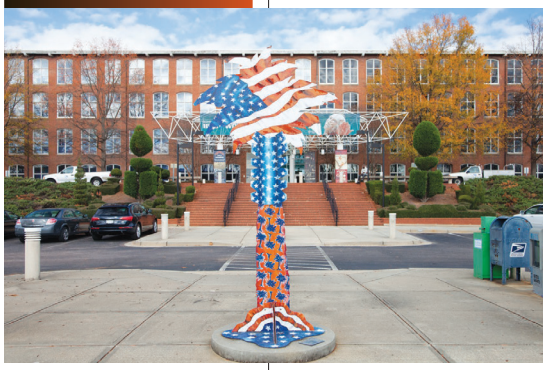

**Culture is a tricky term. In its** narrower meaning, it is perhaps associated with an attachment to the finer arts, such as opera, ballet, and the symphony orchestra. In its broadest meaning, **culture** includes our total way of life—the sum total of all the skills, arts, ideas, customs, language, and folkways that make up our way of life in our particular society. **Popular culture** or "pop culture" refers to those cultural activities that appeal to the general masses.

## Expanding Cultural Opportunities

One of the noticeable and exciting things about modern South Carolina is the expanding cultural opportunities within the state. As citizens, you have many more ways to experience cultural activities and to learn about your culture than were available to your grandparents or even your parents. For example, the astonishing State Museum in Columbia only opened in 1988 and the wonderful aquariums in Charleston and Myrtle Beach opened within the past two decades. The Riverbanks Zoo and Garden in Columbia grew from Happy, the tiger displayed at a service station in the 1960s, to the national award-winning zoo it is today.



## State Standards

**State Standard 5** (T488)

**The student will:**

**8.5.CC Analyze the continuities and changes in South Carolina's identity resulting from the civic participation of different individuals and groups of South Carolinians.**

**8.5.E Utilize a variety of primary and secondary sources to analyze multiple perspectives on the cultural changes in South Carolina and the U.S.**

## Opportunities Everywhere

Learning about our culture is so much easier today than ever before. Almost every little town has a museum or historic house. There are at least 115 museums in the state, mostly small but interesting affairs devoted to local subjects. Besides the local history museums, there are specialty museums that inform and entertain on a particular topic. Visitors enjoy the S.C. Tobacco Museum (Mullins); the Benjamin Mays House Museum (Greenwood); the Rice Museum (Georgetown); and the S.C. Tennis Hall of Fame (Belton). They can even take a train ride at the S.C. Railroad Museum (Winnsboro).

**DID YOU KNOW?**

**In 1987, "American Classic" became the first tea made with 100 percent American-grown tea. Visitors can tour its tea fields and factory at the Charleston Tea Garden near Charleston on Wadmalaw Island.**

## Fairs, Festivals, Food, and Fun

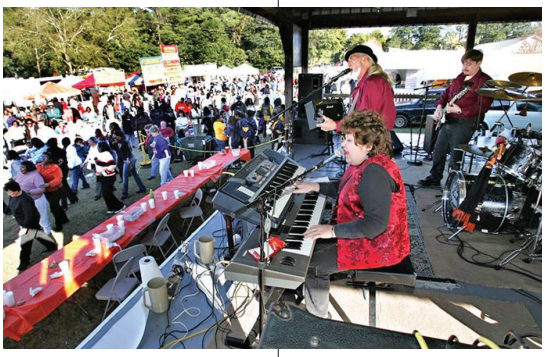

South Carolinians are especially fond of fairs and festivals. They are good events at which to learn, observe, and participate in popular cultural activities. The fair schedule in the fall includes the State Fair in Columbia and several regional and county fairs. These provide the annual thrill of the rides, the specialty foods, and the animal exhibits. All year long there are festivals celebrating almost every imaginable product of the state. Festivals honor seafood and striped bass; eggs, grits, peaches, and peanuts; cotton, cooters, sweetgrass, and strawberries; roses, watermelon, iris, and okra; tobacco, pecans, poultry, and barbeque; and the sentimental favorite—the Chitlin Strut.

**Above: Chitlin connoisseurs from all over gather every year in Salley for chitlins and music at the Chitlin Strut, a tradition since 1965. Chitlins are cooked pig intestines.**

Other festivals celebrate boats, water sports, railroads, and hot-air balloons. A way to learn a little local history is to attend a Revolutionary or Civil War battle reenactment. The Gullah Festival in Beaufort celebrates the Sea Island Gullah culture. Several festivals promote the enjoyment of books and films. There are many music festivals featuring blues, bluegrass, or jazz. The winner of the most intriguing name is Greer's "Albino Skunk Music Festival"!

## Performing and Visual Arts

Of a more serious nature is the **Spoleto Festival USA** in Charleston, established in 1977 by opera composer Gian Carlo Menotti. It is the American version of his Festival of Two Worlds in Spoleto, Italy. This huge celebration of music, dance, theater, and visual arts runs for seventeen days each spring. It features over one hundred performances of plays, opera, ballet, modern dance, classical music, and jazz, in many different venues around the city. Spoleto USA has become a boon to tourism, attracting people from all



## History's Mysteries

If every small town and city in the state has interesting local historical sites, think about your own community. What are the mysteries from history hidden in your own city or town? Is there a story associated with a particular building or house? Is there an intriguing state or federal marker or monument? Why not research your own community, talk to parents and other adults about the history of the town, and make a brochure or booklet on the mysteries and attractions where you live.

## What Fun!

Log onto **https://www.sciway.net/calendar/___.html** (replacing the blank line with the name of the month you are interested in) to locate festivals and facts for that month.

## Using Technology

Log onto the official website for the Spoleto Festival at **https://spoletousa.org/**. How did the festival begin? How has it grown? What would you like to see most at the next Spoleto Festival and why?

## Notes

## Using Technology

Google "South Carolina Ballet" to find out how many cities in our state feature ballet companies and what programs are sponsored by the companies. Would you be interested in visiting one of the ballet companies—or even training or performing there? Why or why not?

## Multidisciplinary Activity: Music and Art

Google "South Carolina Musicians" and visit websites devoted to the famous popular musicians from our state. Make a poster or mobile to illustrate at least ten of the most famous popular musicians or musical groups from South Carolina and share it with your classmates. Try to bring at least one or two recordings to share as well.

## Multidisciplinary Activity: Music

As we've already seen, beach music is a regional genre, or type, of music, that is associated with the Carolinas. Beach music gave us our state dance, the Carolina Shag (which is also the state dance of North Carolina). Some authorities date the beginnings of beach music to North Myrtle Beach in the late 1940s. Think again about beach music. What is it? Are there any particular songs or groups that you enjoy in this style of music and why? Can you explain how beach music is different from at least one other style of popular music you enjoy?

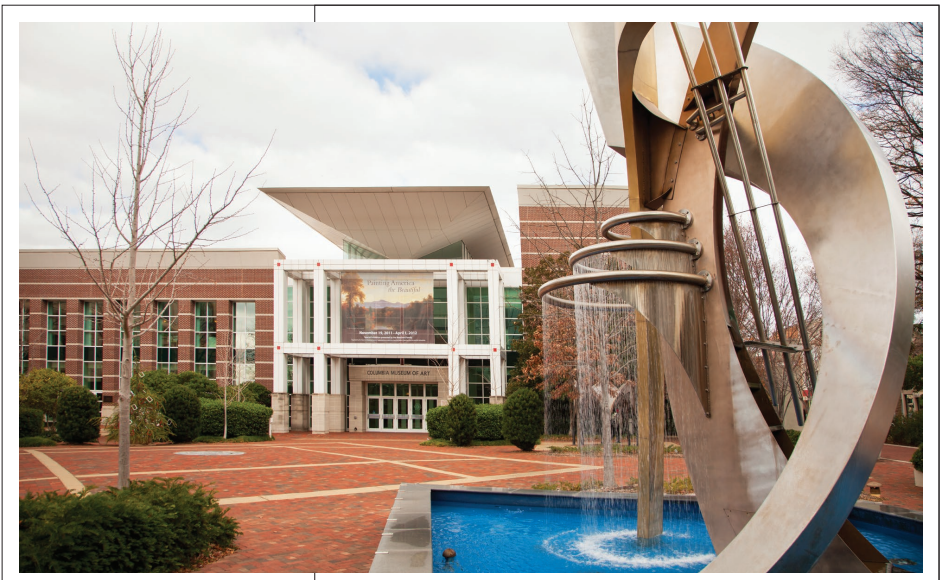

**Above: The Columbia Museum of Art is located in a remodeled department store. Its collection ranges from Renaissance, Baroque, and Impressionist paintings to Asian decorative arts. It also hosts traveling exhibitions. Opposite page, above: The Gibbes Museum of Art in Charleston was established in 1858, and renamed for James S. Gibbes, who donated $100,000 for this building on Meeting Street, completed in 1905. The Gibbes collection consists of over 10,000 works, concentrating on American art, and with many works from South Carolina.**

over the country and beyond. Complementing the "main show" is Piccolo Spoleto (Little Spoleto), which features local and regional artists in about seven hundred performances during seventeen days. Some performances are in regular venues, and some are on street corners. Many are free, making sure some performances are available to everyone.

Though Spoleto is a splashy event, there are important cultural events throughout the year provided by local bands, orchestras, ballet companies, and community theaters. Most of the theater groups are amateurs who perform for the love of theater. The larger cities have professional orchestras, ballet companies, and even opera companies. The quality of these performances has become excellent in recent years. Old opera houses have come back to life. Several colleges and universities also produce high-quality musical and theatrical performances.

In the visual arts, several museums in the state excel. These include the Gibbes Museum of Art in Charleston, the Columbia Museum of Art, and the Greenville County Museum of Art. Bob Jones University in Greenville has one of the finest collections of Renaissance art in the country.

### Changing Communications

The availability of popular music, either in live or recorded form, is powerful evidence of expanding cultural opportunities. Only a few years ago, most teenagers were listening to music played on the few radio channels available to them. Their tastes were guided by a few disc jockeys. Today's technology allows for more individualistic choices in musical tastes.



## Notes

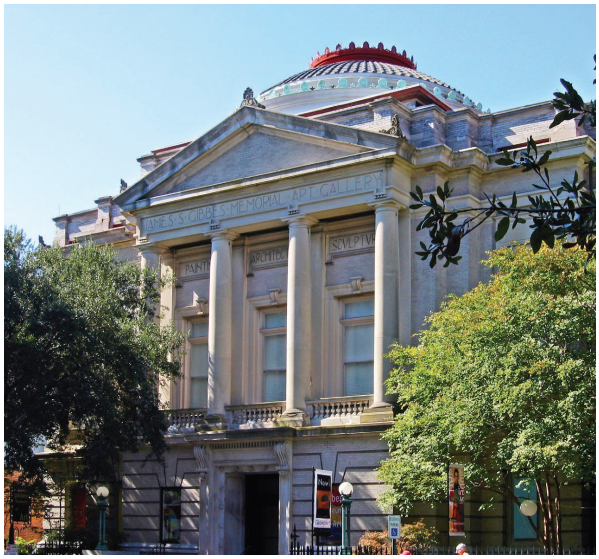

That same technology is changing us in other ways. It is enabling us to form new cultural communities, perhaps with people far away whom we have never met and never will. Texting, tweeting, using Facebook—and whatever new technological marvel will inevitably come out soon—are transforming the world. Devices like "smartphones" and tablets are providing computing power that a few decades ago would have been available only to government and the largest businesses and universities.

## Religion

Religion has always been an important part of South Carolina's culture. Religion has served as a motivation for the creation of many beneficial institutions, including orphanages, schools, colleges, and hospitals. Religion has motivated people to use the government to serve humanitarian purposes. The government helps to take care of the poor and disabled, the elderly and children, the mentally ill and challenged, and people harmed by natural disasters.

Traditionally African American churches have been more openly political than white churches. They have generally promoted liberal political causes while being rather conservative in theology. Since about the 1980s, many white churches have become more openly political and more conservative, expressing strong views on prayer in the schools and other issues. Going against this conservative trend is the change in laws concerning gambling, drinking, and observance of the Sabbath. The lottery has proven popular in spite of the opposition of conservative Christians. Restrictions on drinking

### DID YOU KNOW?

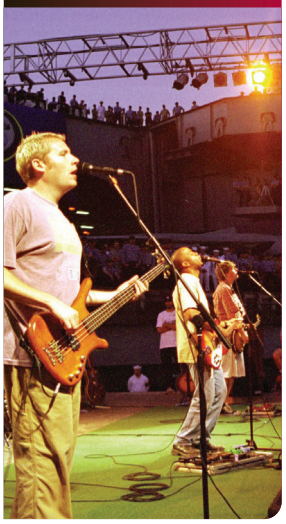

**The popular musicians of Hootie and the Blowfish got their act together at USC in Columbia. Their first album in 1994 sold 16 million copies, the twelfth-best-selling album of all time.**

## Critical Thinking

Revolutions and, in some cases, even democracy have arrived in recent years in several countries of the Middle East and Northern Africa. How have technologies such as Twitter, Facebook, and YouTube contributed to these uprisings begun in 2010? Why do you think large groups of citizens are difficult for government forces to control when uprisings or movements begin as informal social networks using the Internet, social media, and modern technology? Is it harder to control such movements than it would have been to control armed revolutionaries of the past? Why or why not?

## Using Technology

South Carolina's "blue laws" have been around for a long, long time. These special laws controlled what could be sold or what businesses could operate on the Sabbath. There are still blue laws in the state. Google "Blue Laws" and read about the activities that are still avoided on Sundays. There are many legends and myths about the origin of the term "blue laws." Can you find out why that term was used to restrict activities on Sundays?

## Notes

## I Wonder Why?

Although women in our nation began lobbying for the right to vote in the early 1800s, the right to vote was not granted until the 1920 passage of the Nineteenth Amendment to the U.S. Constitution. Voter statistics show that many women even today do not exercise their right to vote. Why do you think people who are eligible to vote do not vote? Why do you think it is important that everyone eligible to vote take advantage of that opportunity?

## Using Technology

Google "South Carolina State Government" and identify the women currently holding positions in the House or Senate, the governor's office, or the state Supreme Court. Prepare a mobile or poster depicting at least ten women who hold such offices, and give a profile of their careers. What do you think made them successful in their runs for public office? Why do you think so few women hold positions of leadership in the state, and why do you think this is changing?

## Critical Thinking

Why do you think women today are attending college at a higher rate than men? Can you list four reasons why a young woman would be going to college today that would not have applied to young women at the end of the twentieth century?

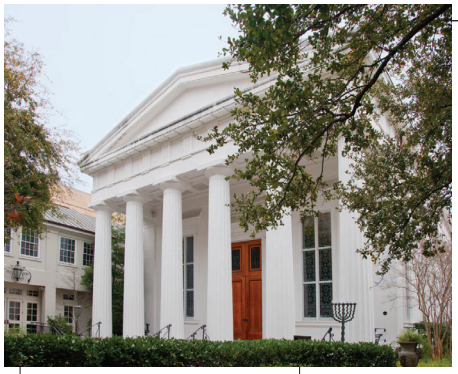

**Above:** In 2010, a woman was selected as the rabbi of South Carolina's oldest synagogue. The Kahal Kadosh Beth Elohim congregation in Charleston was founded in 1749, and is one of the oldest in the country. It is considered to be the birthplace of Reform Judaism. This synagogue was built in 1840.

have gradually been relaxed. Many activities once banned on Sunday are now allowed. Opening stores and theaters on Sunday was once forbidden. Gradually the laws have been changed to allow Sundays to be treated almost like any other day.

Also going against the conservative trend is the rising importance of women in some of the churches. Several denominations have long allowed women to enter the clergy. In a few, women have risen to top leadership positions. In the United Methodist Church (UMC), for example, a woman served as bishop of the South Carolina Conference from 2004 to 2012. The Reform Jewish synagogue in Charleston selected a woman rabbi in 2010. The changes are coming slowly, but women are making progress in a number of religious communities.

### Women in South Carolina and the United States

One measure of the progress of women in society is their participation in the political process. In the 2018 midterm elections, 55 percent of women in America voted, compared to 51.8 percent of men. Those women were mainly voting for men on the ballot because more men run for office and win offices. But numbers are changing. In the congressional elections of 2020, 119 women were elected to the U.S. House of Representatives and 24 women were elected to or already serving in the U.S. Senate. That raised the percentage of women in Congress from 3.6 percent in 1960 to 26.7 percent in 2021.

In state legislative elections across the country, women did slightly better. In 2020, 2,160 women were serving in state legislatures (29.3 percent of the seats). In 2021, South Carolina women held 30 seats in the General Assembly, or 17.6 percent. South Carolina ranks fifth to last nationally in percentage of women in state legislatures. In 2021, only one of South Carolina's congressional delegation was female.

Women in higher education present a much different picture. Women are graduating from college at a higher rate than men. Of the 51,360 degrees awarded in 2016 from South Carolina colleges, graduate, and professional schools, 58.6 percent were women. That was not always the case. When Frances Guignard Gibbes registered as a student at South Carolina College (now USC) in 1895, she was alone and she was not welcomed. The faculty and all-male student body were hostile to her, and the college president advised her father to withdraw her. But she stayed and finally gained acceptance. After that, women began to slowly enter the college.

Gibbes's experience looks easy compared to the experience of the first woman to enter the Citadel as a student exactly one century later. Shannon Faulkner was admitted by court order in 1995 into the all-male institution



## Notes

with a proud, tough, military reputation. The male students celebrated when she withdrew after the first week. She claimed psychological abuse and physical exhaustion. (Many male students exit early each year as well.) But women persisted. In 1996, two women, Nancy Mace and Petra Lovetinska, came in, endured, and thrived. Both graduated. In 2021, 13 percent of the South Carolina Corps of Cadets were women. The number of women attending colleges of all sorts in the state indicates they are preparing for full participation in the life of South Carolina.

### Race Relations

South Carolina has been a multiracial society and culture from its beginning. Efforts to keep those peoples separate and their cultural influence at arm's length have failed. Today we see all sorts of evidence of South Carolina becoming a united society. The easy comfort with which all hues of people share schools, restaurants, theaters, parks, hotels, and workplaces demonstrate a new community spirit. The fact that representation in government more nearly represents the racial groups in the society shows a new community. The population of the state is 28 percent black. In 2021, almost 26 percent of the members of the General Assembly were black. From 2010 to 2017, the governor was a minority woman. In the 2020 general election, one of the seven elected U.S. House members was black. There had been two U.S. House members until 2013, when Governor Haley appointed Congressman Tim Scott to fill a U.S. Senate vacancy. Scott became South Carolina's first black U.S. senator, and he won a full term in 2016. While most neighborhoods are largely one race or the other, most have some degree of integration—another evidence of a new community. And there has been a settlement of sorts with the ancient peoples of this area with the Catawba land dispute settlement in 1993.

Progress has been real and encouraging, but the new community is not perfected. It probably never will be, because humans are not perfect. Inequalities and poverty still exist and injustices occur. People still hurt each other physically and mentally because of racial and class differences. Yet we South Carolinians are realizing that what joins us together is much stronger than what divides us. We live in a beautiful state that calls on every one of us to pitch in to help build the new community.

**DO YOU REMEMBER?**

1. Define in sentence form: culture, popular culture, Spoleto Festival USA.
2. In addition to Spoleto, where can South Carolinians go to experience live music and theater?
3. What percentage of degrees awarded from South Carolina colleges, graduate, and professional schools in 2016 were awarded to women?

**HAVE YOU SEEN...**

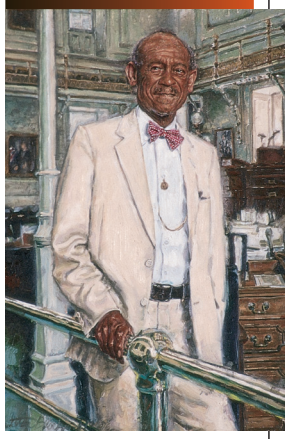

the portrait of I. DeQuincey Newman at the State House in Columbia? The former head of the NAACP in South Carolina, Newman was the first black person in the twentieth century to be elected to the South Carolina Senate. He was elected in 1983 from a district that was 64 percent white.

## Research and Report

Upon his selection in December of 2012, Tim Scott became only the eighth African American to serve in the U.S. Senate. Research the seven previous black U.S. senators. Find out when they served and what states they represented. Then list three interesting facts about each of them.

## ASSESS

### Answers to "Do You Remember?"

1. **Culture** includes our total way of life—the sum total of all the skills, arts, ideas, customs, language, and folkways that make up our way of life in our particular society. **Popular culture** or "pop culture" refers to those cultural activities that appeal to the general masses. The **Spoleto Festival USA** is a huge celebration of music, dance, theater, and visual arts, established in 1977 by Gian Carlo Menotti, that runs for seventeen days each spring.
2. They can go to Piccolo Spoleto, to events provided by local bands, orchestras, ballet companies and community theaters (both amateur and professional). They can visit some of the revitalized opera houses and attend performances at colleges and universities.
3. Of the 51,360 degrees awarded in 2016, 58.6 percent were to women.

## Notes

## What an Exciting Career

Although space exploration programs have been cut, there are still good careers to be had with NASA. Research their website and discover the types of careers that are still available.

# *Of* SPECIAL INTEREST

## My Journey from Columbia to NASA

**Former NASA administrator Charles F. Bolden Jr. looks back over the journey from his hometown of Columbia to outer space and offers words of encouragement to students.**

"Whenever I am asked about the influences that led me to pursue a career as a U.S. Marine, an astronaut, and eventually as the administrator of America's storied space agency, NASA, I hearken back to my days growing up in Columbia, South Carolina. It was there, under the loving guidance of my parents, both of whom were teachers, that I learned the values of hard work, perseverance, and service to community and country that have made all the difference in my life. South Carolina's struggle to abandon the segregationist path also taught me about the power of redemption and reconciliation. I will never forget the lessons instilled in me by my teachers at Columbia's W. A. Perry Middle School and C. A. Johnson High School. They taught me that no matter the odds, I should always follow my dreams and stay in school. I took their advice to heart, and it has given me the strength to break barriers and achieve goals that were unthinkable for a southern-born African American fifty years ago.

"As you continue to study the history of this great state, I urge you to remember and learn from the mistakes of the past, but not to dwell on them. Instead, focus your attention on the many outstanding South Carolinians who devoted their lives to making this world a better place.

"As a child, I found inspiration from the lives of people like Mary McLeod Bethune of Mayesville, a descendant of slaves, who advised four presidents and founded Florida's Bethune-Cookman College. I was also inspired by General William C. Westmoreland of Spartanburg County, who was one of the most accomplished military leaders in American history. I also admired Sarah and Angelina Grimke of Charleston, who during the nineteenth century fought for the abolition of slavery and the rights of women. And I was also fortunate to call Dr. Ronald E. McNair of Lake City my friend and mentor. Dr. McNair was the second African American to fly in space and was one of seven astronauts who lost their lives during the 1986 Shuttle *Challenger* disaster. It was he who inspired me to apply for the NASA Astronaut Program when I doubted my ability to be accepted.

"My journey from Columbia, South Carolina, to NASA has not always been easy, but I am grateful for the lessons and the people who helped me along the way. As the son of teachers and a big believer in the power of education to change the world, I leave you with the words of a great South Carolinian. Mary McLeod Bethune once said, 'We have a powerful potential in our youth, and we must have the courage to change old ideas and practices so that we may direct their power toward good ends.' That is our mission and this is your moment. All the best!"

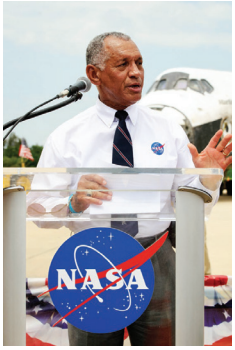


**Charles F. Bolden (left and opposite page) participated in four space shuttle missions and later served as administrator of NASA.**



## Notes

# COVID-19

**The year 2020 was a unique time in South Carolina's history.** Many schools did not allow in-person classes. Restaurants canceled indoor dining. People were told: stay six feet apart, wash hands often, and avoid touching your face. People began to wear masks in public. These new practices were all because of a disease called COVID-19.

In December 2019, in Wuhan, China, sick people began arriving at hospitals with high fever, headaches, sore throats, and coughs. Many had pneumonia, an infection that caused lungs to fill with fluid. This new illness did not respond to usual treatments, and it killed many patients. Doctors began to work with scientists to find the cause of the disease and how it was spread.

Wuhan is a huge city. Its population is more than double the population of our entire state! Businesspeople from around the world visited Wuhan. Some unknowingly became infected with this new disease before they flew away to other parts of the world, including the United States.

Scientists quickly learned that the disease was caused by a tiny germ called a virus. Viruses can make us sick, but they need to live inside another creature to survive. Scientists quickly identified the virus that caused a contagious disease they named COVID-19. The disease was being spread through droplets in the air when an infected person coughed, sneezed, or even sang! Droplets containing the virus that landed on another person's eyes, nose, or mouth could cause infection as the virus made its way into the person's lungs.

From January 21 to February 23, 2020, doctors in the United States counted only 14 cases of COVID-19. All of these patients had traveled to the United States from China. Because the disease was spreading quickly, the World Health Organization declared an emergency on January 31, 2020, and said the pandemic was now a worldwide problem. Just a few weeks later, the first U.S. case of COVID-19 was found in a person who had not been to China. On March 6, 2020, South Carolina reported its first cases. Throughout 2020, the number of cases continued to rise. Between March 6 and the end of the year, 283,424 South Carolinians were diagnosed with a confirmed case of COVID-19.

As people began to realize the disease was serious, they started buying more toilet paper, paper towels, and other household supplies, causing shortages in stores. Hospitals and doctors' offices could not get enough masks, gloves, and other essential supplies for staff and patients.

Many people were told to work from home while others lost their jobs as businesses shut down. People who had the disease or might have come in contact with a sick person were told to quarantine for up to two weeks. Children were not allowed back to their classrooms so teachers had to use technology in different ways to teach their students.

Hospitalizations rose steadily throughout the year. South Carolina reached a high of 2,036 hospitalized patients, with hospitals at 81.8 percent of capacity, at year's end.

President Donald Trump put together a team to seek out better treatments for COVID-19. He also empowered scientists to develop a vaccine against the disease. This work was accomplished in record time. The first vaccine was given on December 14, 2020, to a nurse in New York. Soon vaccinations began in South Carolina; however, vaccine distribution took longer than expected all across the country. By year's end, only about 35,000 South Carolinians had been vaccinated. In January 2021, President Joe Biden put together a team to speed up the vaccination process. The president believed that vaccinating people more quickly was the best way to stop the virus.

In 2020, you lived through a historic year. In the future, people will ask about this year. What was it like? How did the pandemic affect your life? You will be able to answer those questions because you were there!



## A Seal of Approval

Pull up the Seal of South Carolina and notice the two foreign phrases on the seal. *Dum Spiro Spero* is a Latin phrase for "While I Breathe I Hope." *Animis Opibusque Parati* means "Prepared in Mind and Resources." Review the meaning of both Latin quotations as they apply to today. Give an example of what you learned in this course that is an illustration of each quote.

Explain in writing the message you think is on the left side of the seal. What about the right side? In what ways can the message on the right side apply today?

Teacher Note: The seal is made up of two distinct elliptical areas, linked by branches of the palmetto tree. The image on the left is dominated by a tall palmetto tree and another tree, fallen and broken. This scene represents the battle fought on June 28, 1776, on Sullivan's Island. Of course, the standing tree represents the victorious Patriots, and the fallen tree is the British fleet. Banded together on the palmetto with the motto *Quis Separabit?* ("Who Will Separate Us?") are twelve spears that represent the first twelve states of the Union. A picture of a woman walking over a shore covered in swords and daggers represents hope and the overcoming of danger. (She is Spes, the Roman goddess of hope.) The sunrise in the background symbolizes a new day for South Carolina. (**www.netstate.com**)

## Notes

_____
_____
_____
_____
_____
_____
_____
_____
_____
_____

## State Pride

**Think back through your work in South Carolina studies and identify at least ten things that make you proud to be a South Carolinian.**

## CHAPTER REVIEW

### Reviewing People, Places, and Things

1. Richard W. "Dick" Riley
2. Department of Health and Environmental Control
3. Nimrata "Nikki" Haley
4. Charleston
5. David M. Beasley
6. Ernest A. Finney Jr.
7. Iraq
8. James H. "Jim" Hodges
9. Carroll A. Campbell Jr.
10. William "Bill" Clinton

### Understanding the Facts

1. Beginning in 2012, South Carolina elects seven representatives, not six.
2. The BMW plant was built in the Upstate in the mid-nineties. By 2017, the workforce at BMW had grown from 1,200 to over 9,000. That factory has led to many other factories, including the first U.S. Volvo plant, which opened in 2018 in Berkeley County.
3. Force Protection
4. Metro area counties are seeing their per capita income increase; rural counties continue to have slow growth and stagnant incomes.
5. There is a steady flow of federal money into the state for military bases in the Midlands and along the coast. Tourism is the other income source, with Charleston being one of the nation's top tourist cities. Other areas draw tourists as well.
6.

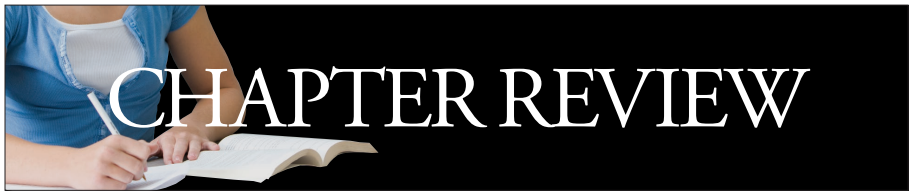

Growth brings more people, cars, and housing, which contribute to

# CHAPTER REVIEW

### Chapter Summary

South Carolina has experienced many changes during the last two decades, as have all of the states. After several years of economic hardships nationwide, South Carolina is seeing more industry coming her way. With the growth of industry comes the expectation of more jobs for South Carolina's growing population. The Hispanic population is the fastest-growing minority in the state and contributes to the expanding economy.

With industrial growth has come concern for its impact on the environment. State government continues to work to assure the citizens that their environmental safety is a top concern. While military bases have been closing across the nation, South Carolina continues to train soldiers for combat at Fort Jackson in Columbia.

Although South Carolina has not been without her share of problems, the elected leaders of the state work together to bring a better life for the citizens of South Carolina.

### Activities for Learning

#### Reviewing People, Places, and Things

Fill in each blank with the correct person, place, or term. Note that not all choices will be used.

Afghanistan
Carroll A. Campbell Jr.
Ernest A. Finney Jr.
David M. Beasley
Iraq
Jean Toal
Columbia
Matthew Perry
Charleston
Nimrata "Nikki" Haley
Department of Health and Environmental Control
Richard W. "Dick" Riley
William "Bill" Clinton
James H. "Jim" Hodges
Department of Health and Environmental Control

1. _____ strengthened the governor's office by pushing through a constitutional amendment for the governor to serve two terms.
2. The state agency in South Carolina that regulates the quality of air, water, and waste disposal is the _____.
3. _____ became the first female governor of South Carolina when sworn into office in January 2011.
4. _____ is one of the top tourist cities in the United States.
5. Some political analysts believe _____ was defeated in his bid for reelection as governor because of his stand on removing the Confederate flag from atop the State House.
6. The first African American to be appointed to the South Carolina Supreme Court is _____.
7. The United States invaded _____ in 2003 because of reports that it had weapons of mass destruction.
8. _____ is a former governor who is credited with establishing a state lottery to benefit education.
9. The Republican Party in South Carolina became more powerful under the leadership of _____ as governor.
10. _____, elected president of the United



### Notes

States in 1992, became the first Democrat in that office since Jimmy Carter's term expired in January 1981.

## Understanding the Facts

1. How has South Carolina's population growth affected the number of representatives the state sends to the U.S. Congress?
2. What impact has BMW had on South Carolina's economy?
3. What Charleston plant is a major manufacturer of rebuilt military armored vehicles?
4. How has the dynamic growth of new industries affected the metro area counties? The rural counties?
5. What are two major contributors to the economic well-being of South Carolina, and how do they contribute to the state's economy?
6. What are some of the environmental concerns that arise with the growth of industry and tourism in South Carolina?
7. What military challenge occurred in the early 1990s?
8. What brought about the war in Afghanistan in the first decade of the twenty-first century?

## Developing Critical Thinking Skills

1. If someone from a state in the Northwest section of the United States asked you what you like best about South Carolina, what would you tell that person?
2. Why is it important for all eligible voters to vote in state, local, and national elections?
3. Describe the population diversity of South Carolina.

## Writing across the Curriculum

Transparency in government has become a hot topic in the twenty-first century. Write a one-page report on how transparency can strengthen the relationship between elected officials and their constituency.

## Exploring Technology

Using one of the online travel sites (Expedia, Orbitz, Travelocity, etc.), compare the cost for two people in South Carolina to attend the Spoleto Festival in Italy for one week to the cost of attending the Spoleto Festival in Charleston. You must include airfare and hotel in addition to food estimates and ticket costs.

## Applying Your Skills

Using a highway map of South Carolina, calculate how long it would take you to travel in a car from your hometown to one of these cities: Charleston, Greenville, Columbia, Hilton Head.

Using the current average price of a gallon of gasoline and assuming that your car averages 18 miles per gallon, how much will it cost you to go on this trip?

## Building Skills: Decision Making

You have to make decisions every day. As you undoubtedly know, some decisions are harder to make than others. For those difficult cases, you can use a step-by-step process to reach your decision. Always remember, however, that when you make a wrong decision, you can use that experience when you have to make another difficult decision.

Here is one step-by-step process to help you make good decisions.

1. Identify the problem.
2. List alternatives you have to deal with the problem.
3. Choose the alternative that you believe will work the best.
4. Act on your decision.
5. Evaluate your decision using the outcome that resulted from that decision.

### Try This!

Your school is having student body elections and you want to run for office, but one of your best friends wants to run for the same position as you. Go through the first four steps of the step-by-step process above and explain what you would do.



## Notes

air and water pollution. Erosion is a great concern in coastal areas. The state is constantly working to find solutions for storage of toxic wastes.

7. The Gulf War occurred when Iraq invaded Kuwait. President George H. W. Bush sent troops to liberate Kuwait, a country we depended on for oil.
8. When the terrorist attacks of September 11, 2001, were traced to Afghanistan, President George W. Bush sent American troops into Afghanistan.

## Developing Critical Thinking Skills

1. Answers will vary.
2. Answers will vary.
3. Answers will vary.

## Writing across the Curriculum

Answers will vary.

## Exploring Technology

Answers will vary.

## Applying Your Skills

Answers will vary.

## Building Skills: Decision Making

Answers will vary.